PENSAMIENTO MATEMÁTICO

By acrbio

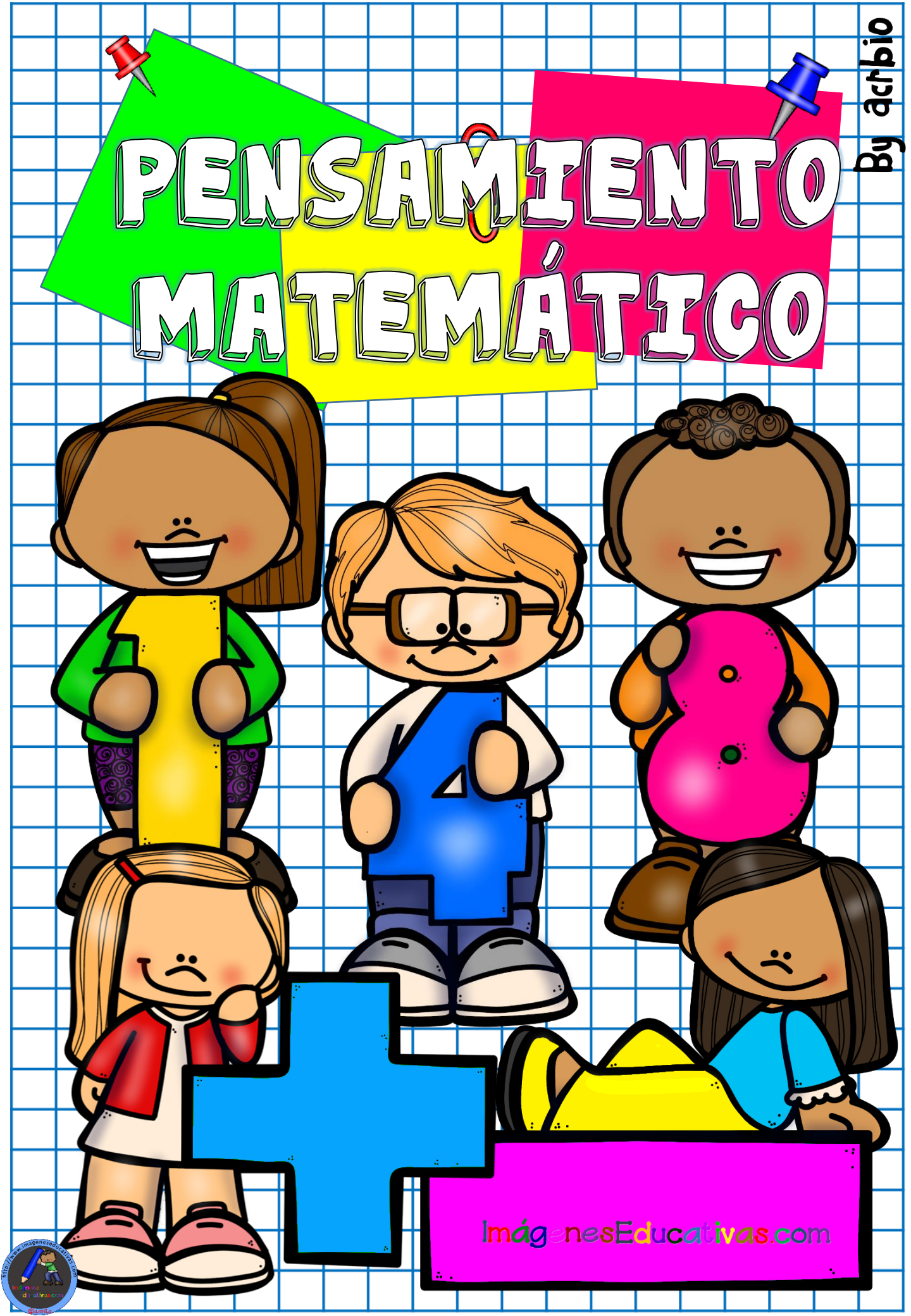

Nombre_____Fecha:_____

By achbio

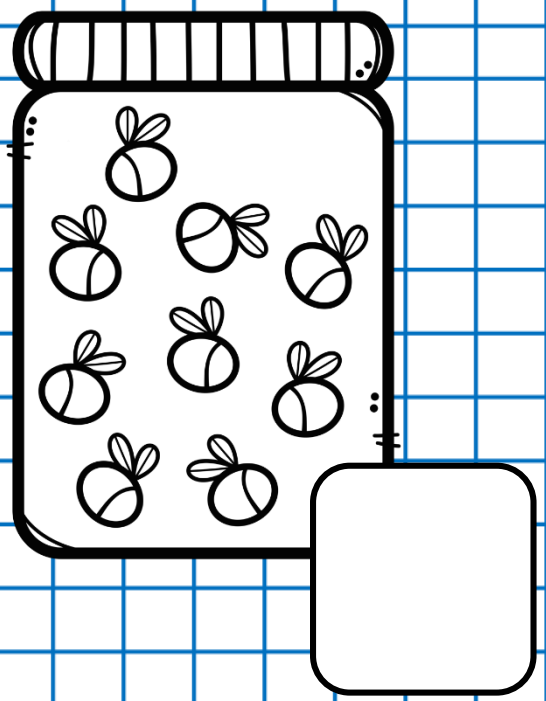

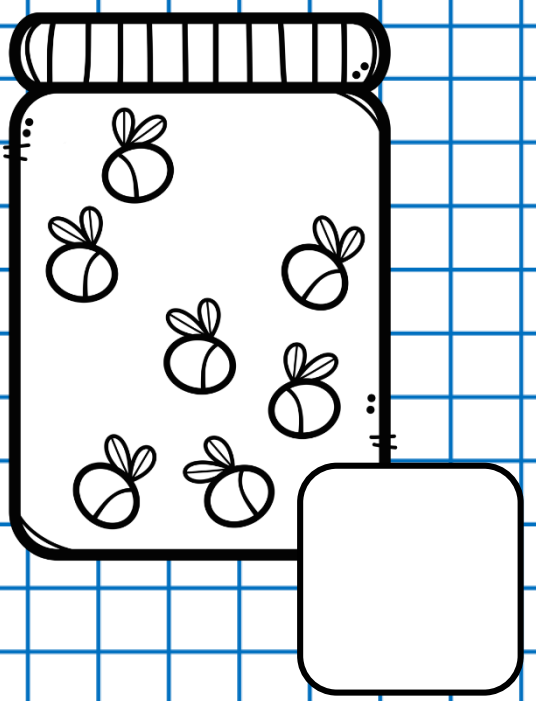

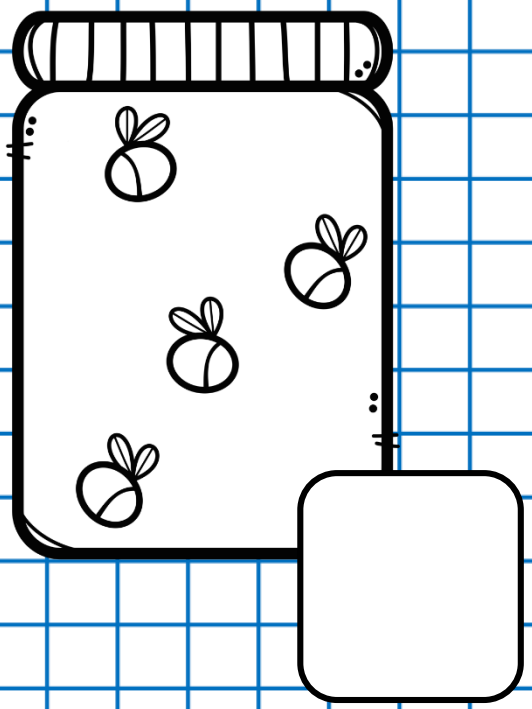

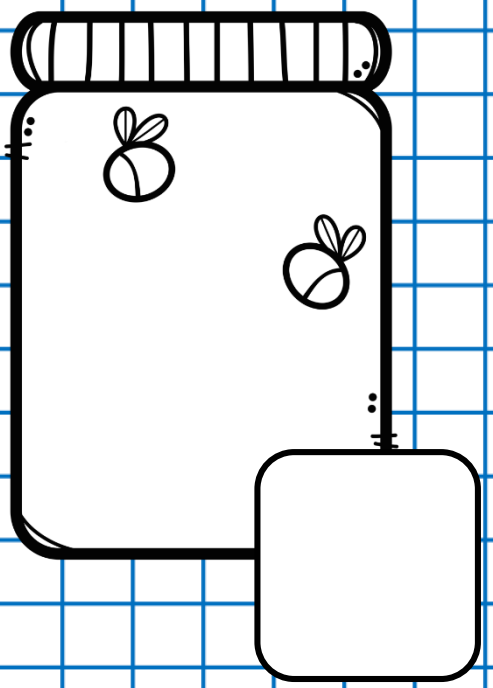

Instrucciones: Cuenta y completa.

ImágenesEducativas.com

Nombre_____Fecha:_____

By acrbio

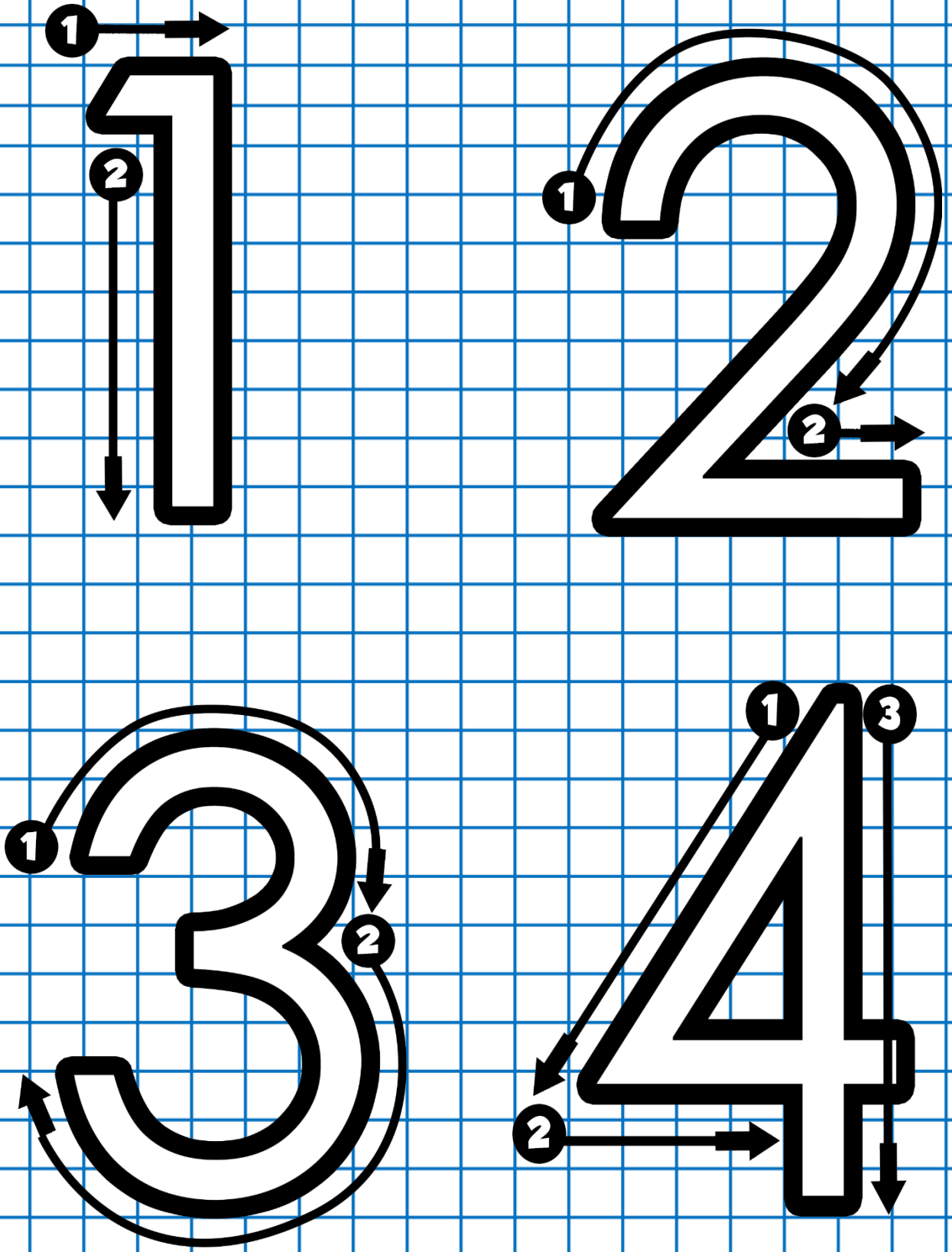

Instrucciones: repasa.

ImágenesEducativas.com

Nombre_____Fecha:_____

By achbio

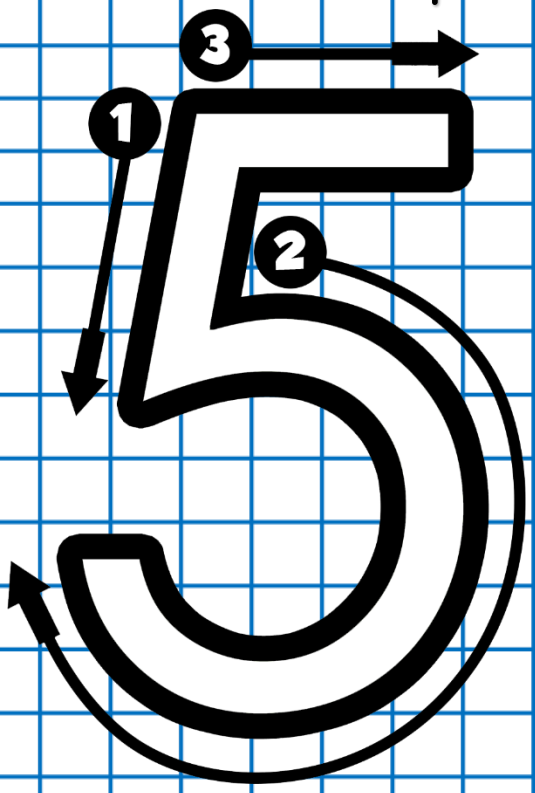

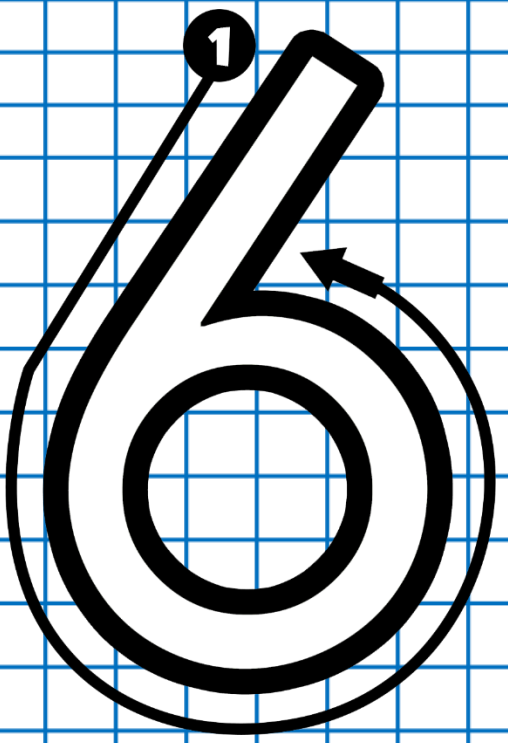

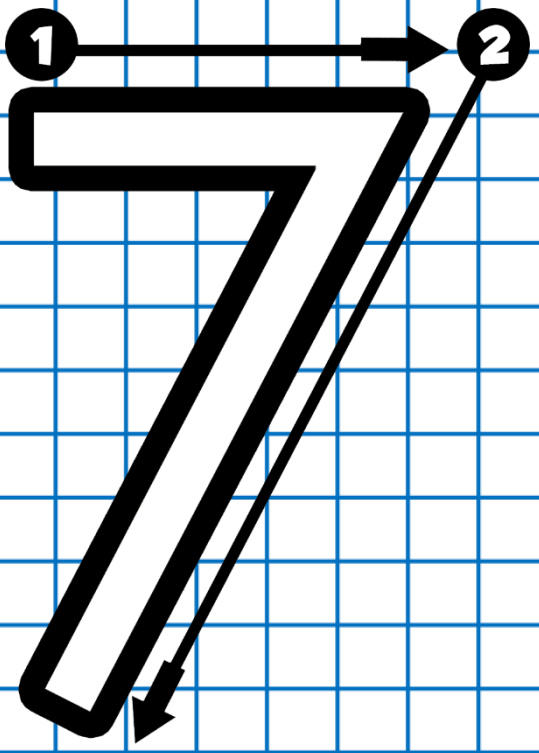

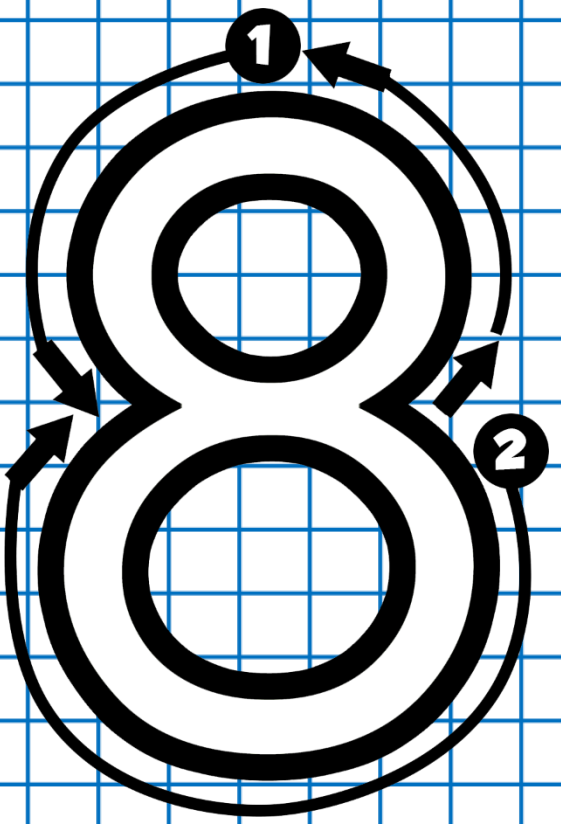

Instrucciones: repasa.

ImágenesEducativas.com

Nombre_____Fecha:_____

By acrbio

Instrucciones: Completa la línea numérica.

2

0 1 2 3 4 5 6 7 8 9 10

7

0 1 2 3 4 5 6 7 8 9 10

6

0 1 2 3 4 5 6 7 8 9 10

ImágenesEducativas.com

Nombre_____Fecha:_____

By acrbio

Instrucciones: Completa la línea numérica.

5

0 1 2 3 4 5 6 7 8 9 10

9

0 1 2 3 4 5 6 7 8 9 10

8

0 1 2 3 4 5 6 7 8 9 10

ImágenesEducativas.com

Nombre_____Fecha:_____

By acrbio

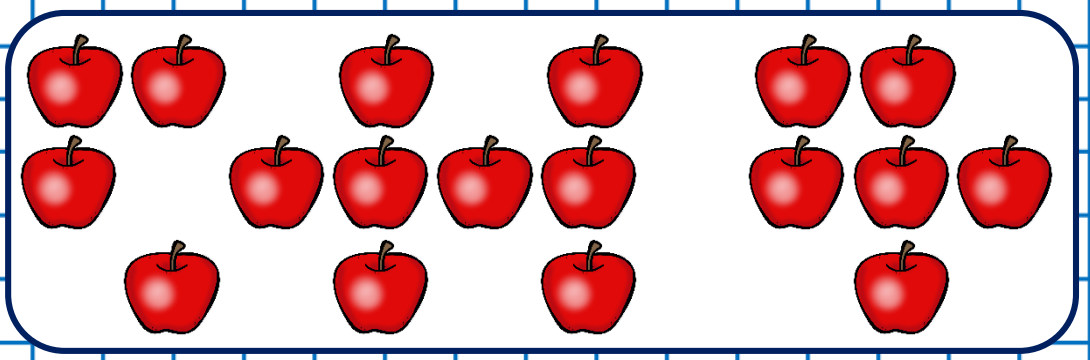

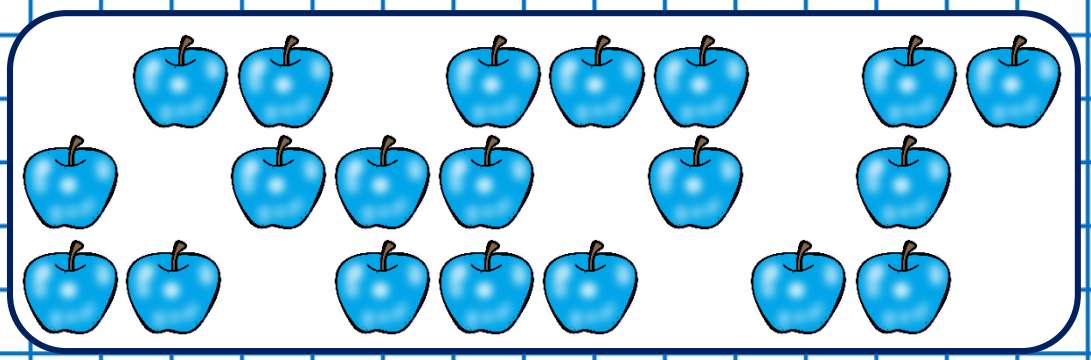

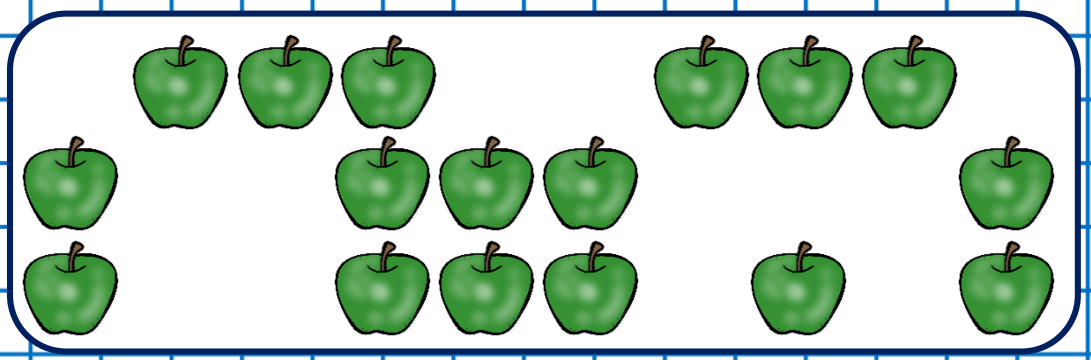

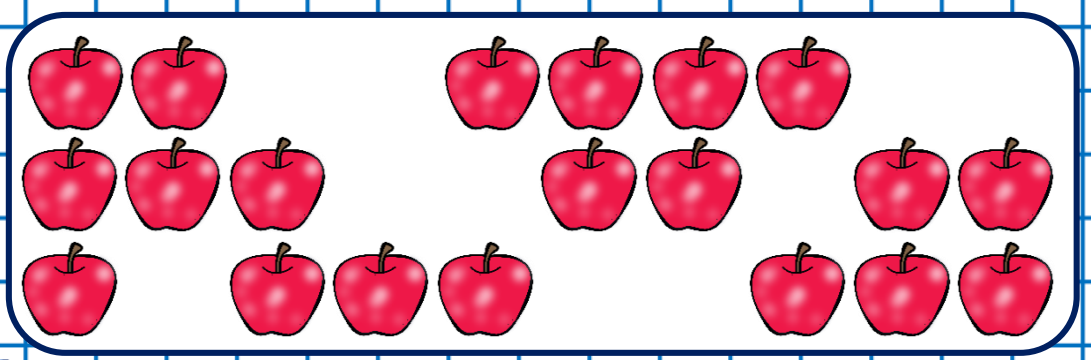

Instrucciones: cuenta las frutas

ImágenesEducativas.com

Nombre_____Fecha:_____

By acrbio

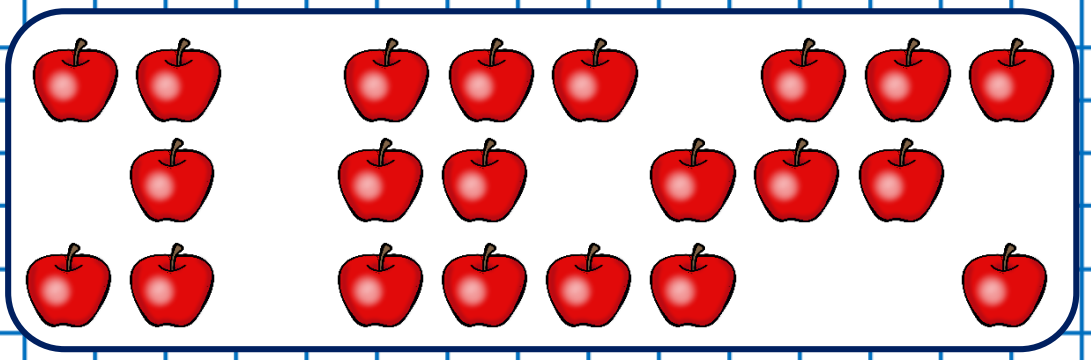

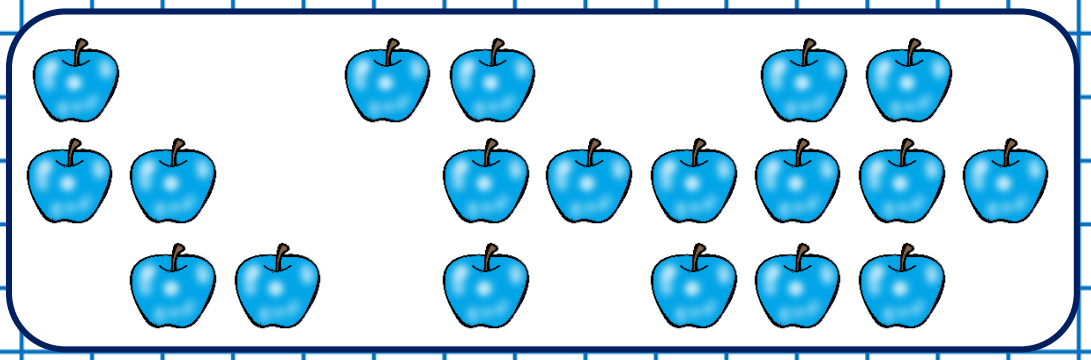

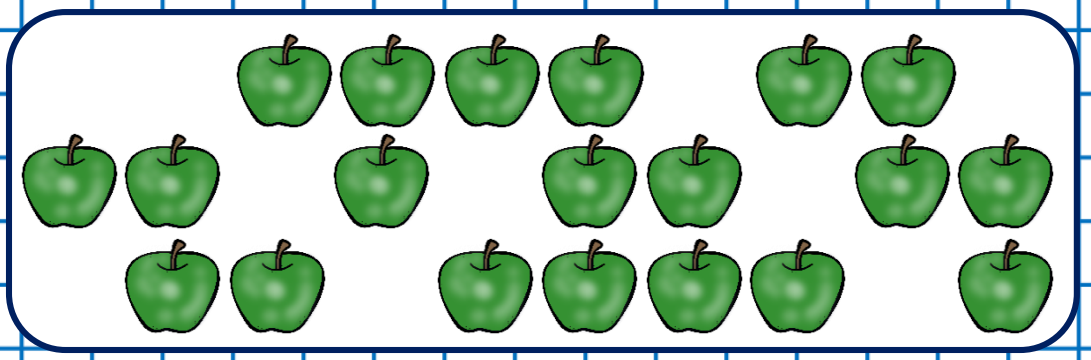

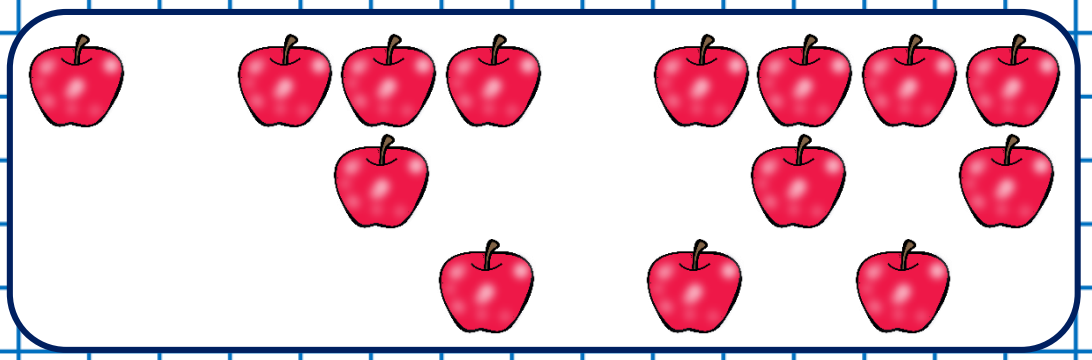

Instrucciones: cuenta las frutas

ImágenesEducativas.com

Nombre_____Fecha:_____

By acrbio

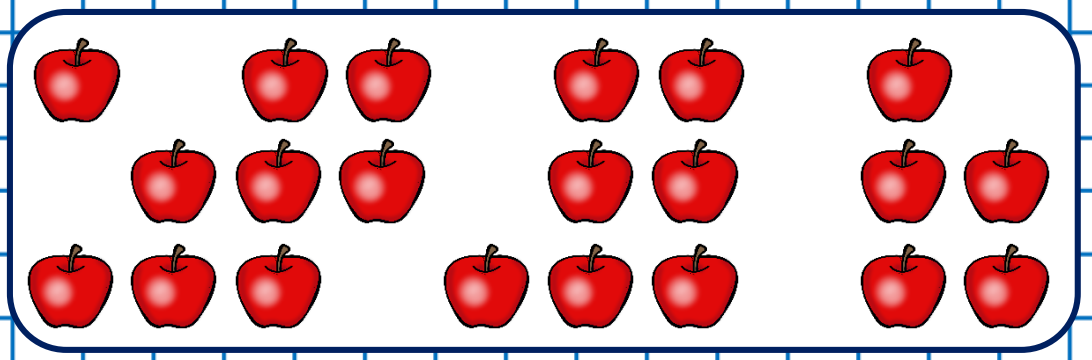

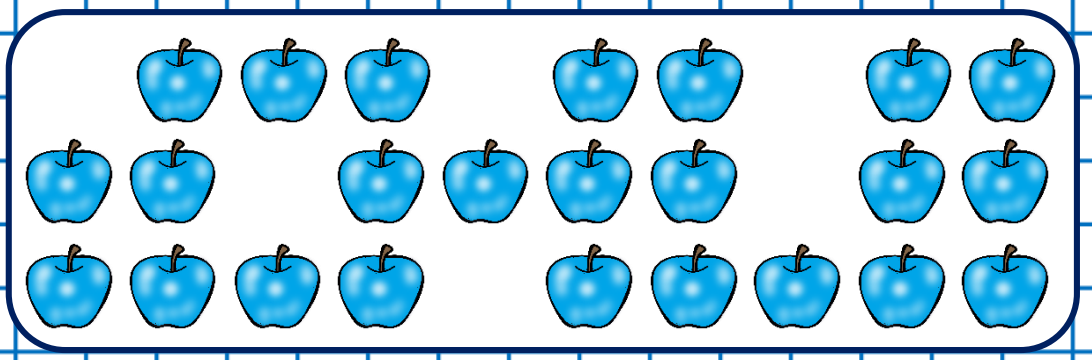

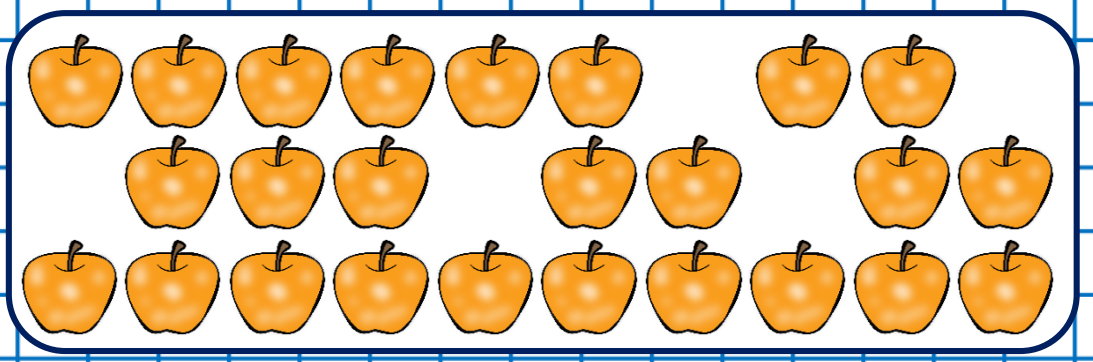

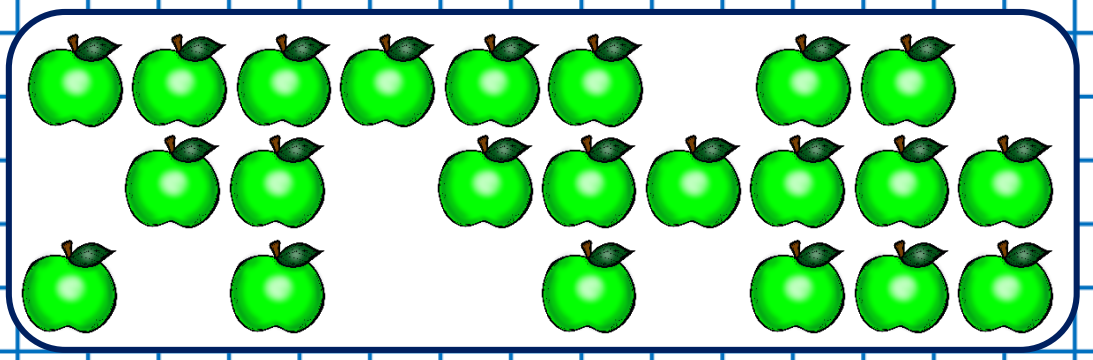

Instrucciones: cuenta las frutas

ImágenesEducativas.com

Nombre_____Fecha:_____

By acrbio

Instrucciones: cuenta las frutas y completa.

10				
9				
8				
7				
6				
5				
4				
3				
2				
1				
	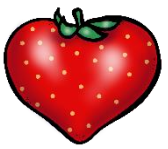	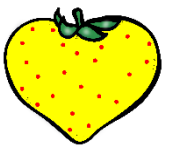	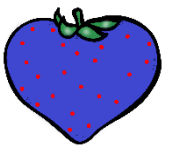	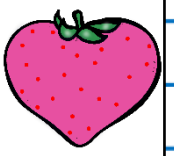

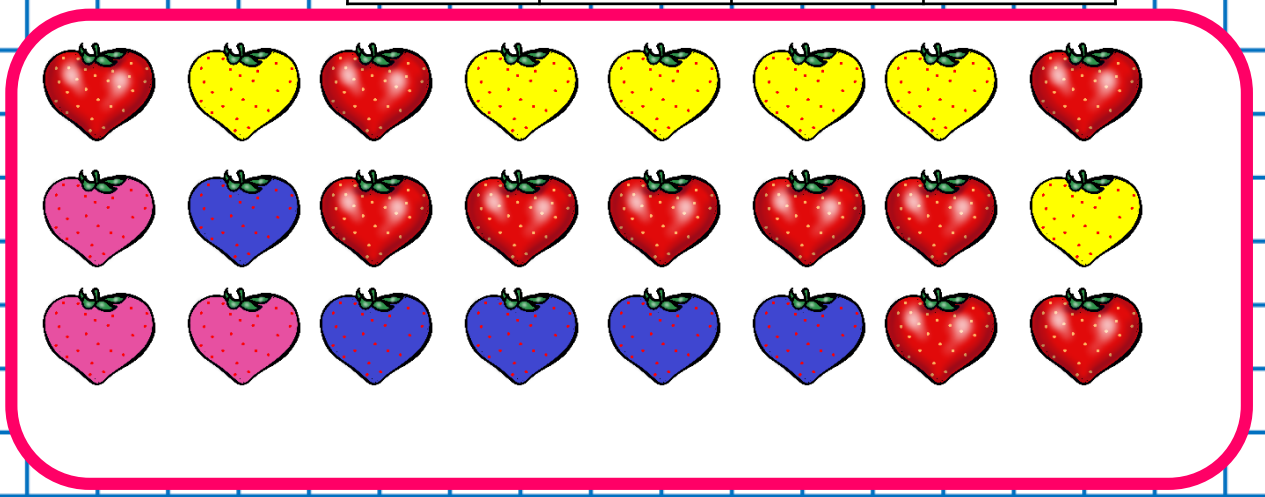

ImágenesEducativas.com

Nombre_____Fecha:_____

By acrbio

Instrucciones: cuenta las frutas y completa.

10				
9				
8				
7				
6				
5				
4				
3				
2				
1				
	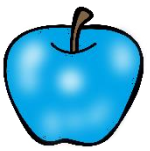	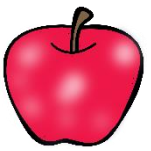	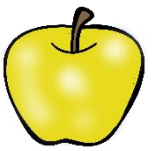	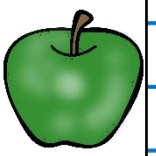

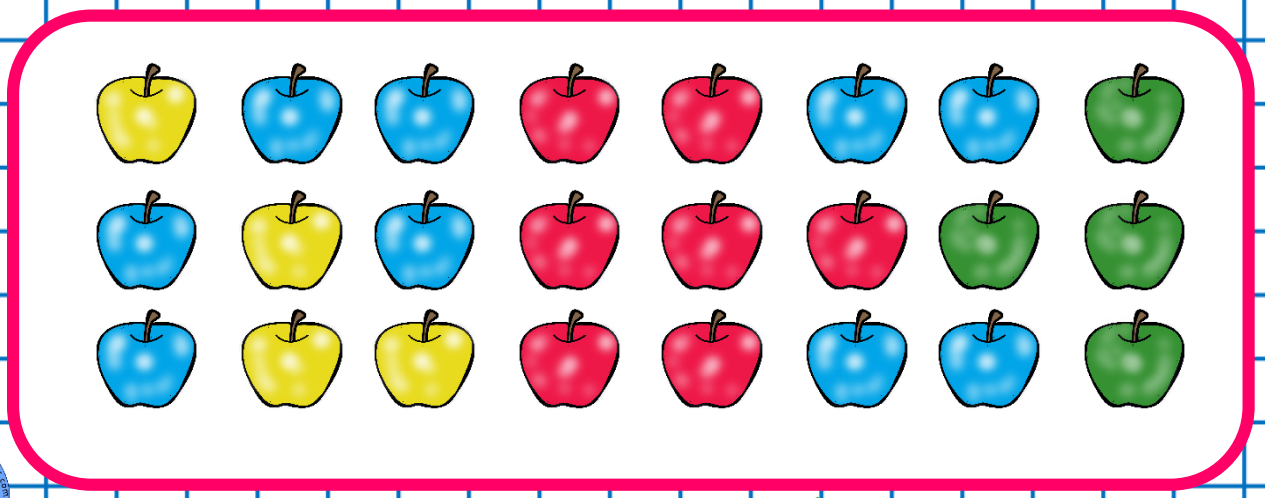

ImágenesEducativas.com

Nombre_____Fecha:_____

By acrbio

Instrucciones: cuenta las frutas y completa.

10				
9				
8				
7				
6				
5				
4				
3				
2				
1				
	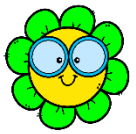	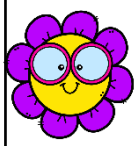	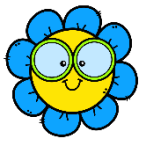	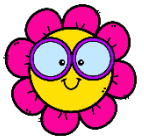

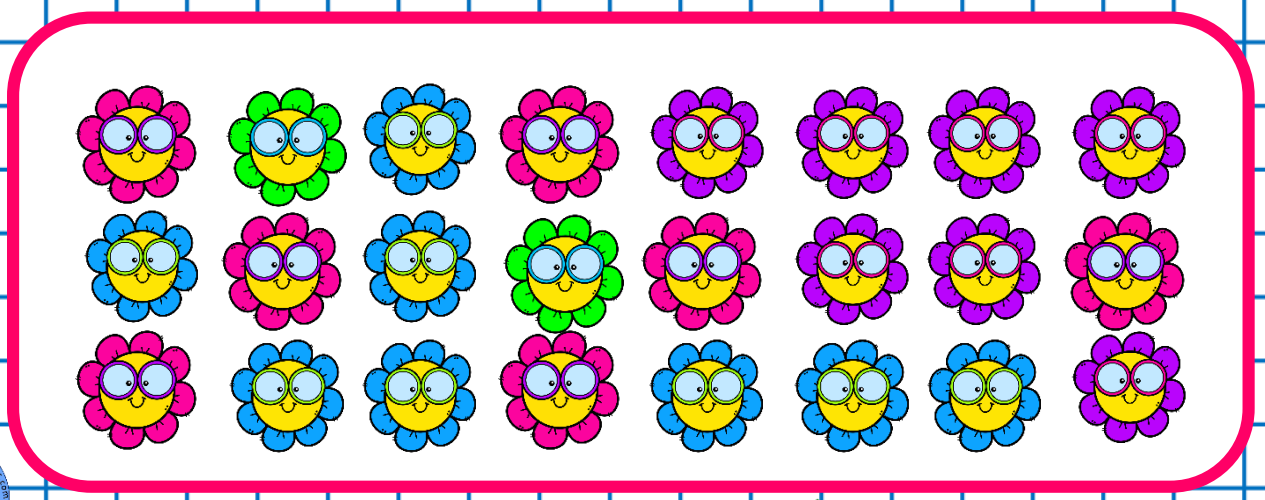

ImágenesEducativas.com

Nombre_____Fecha:_____

By achbio

Instrucciones: relaciona cantidad grafía.

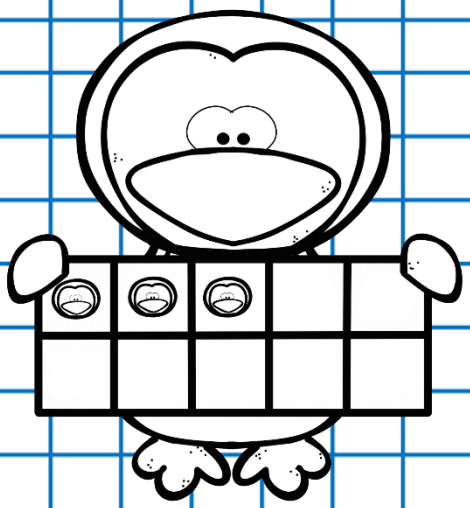

1
2
3

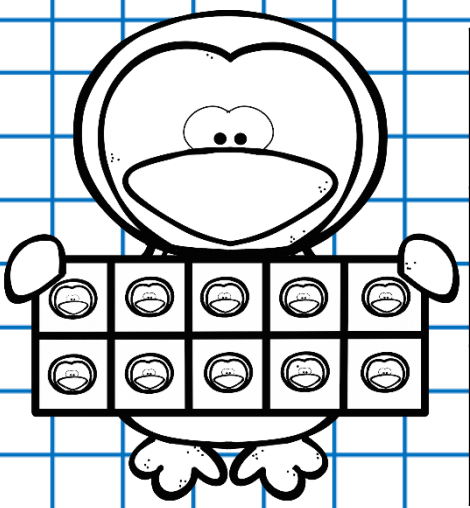

10
11
9

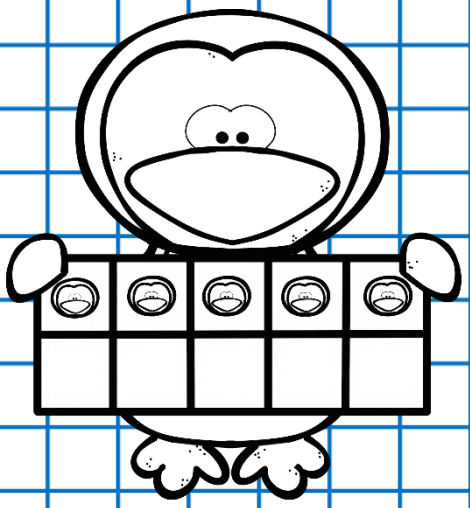

4
3
5

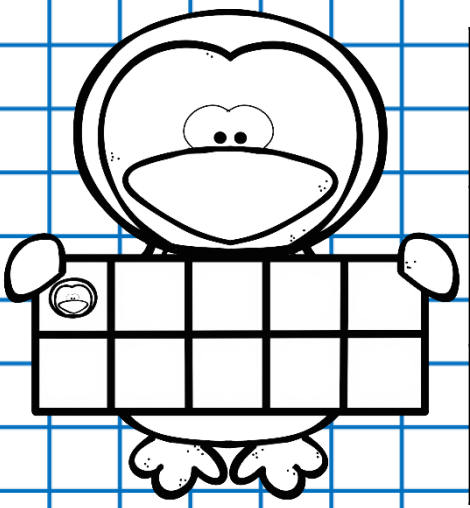

3
2
1

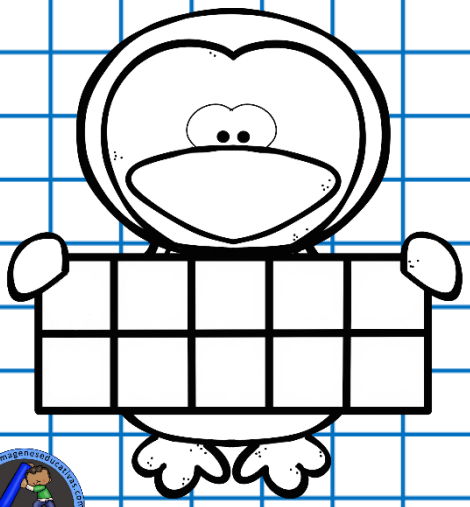

1
0
3

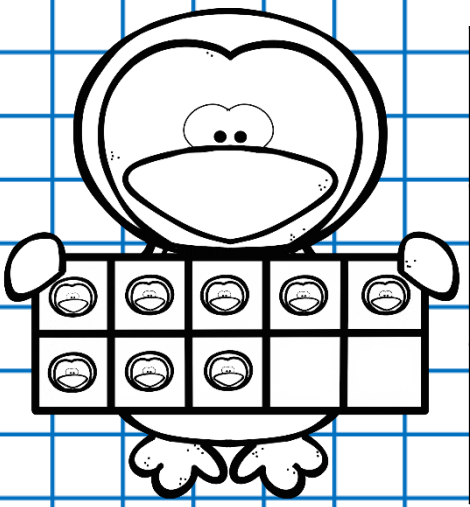

5
7
8

ImágenesEducativas.com

Nombre_____Fecha:_____

By acrbio

Instrucciones: relaciona cantidad grafía.

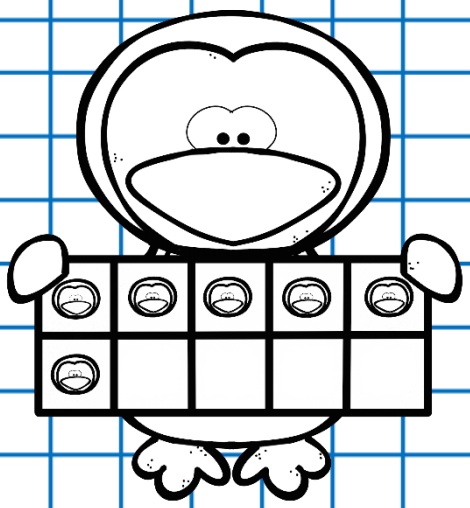

5
6
7

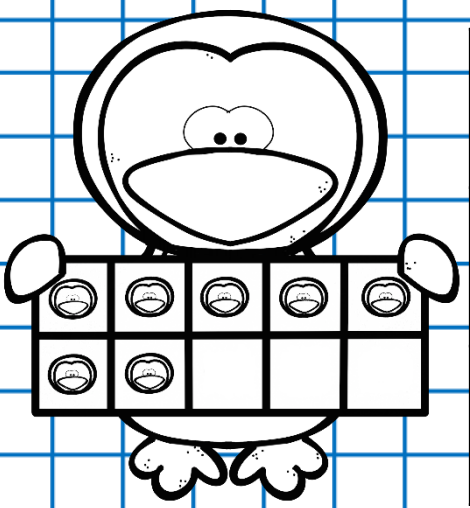

8
9
7

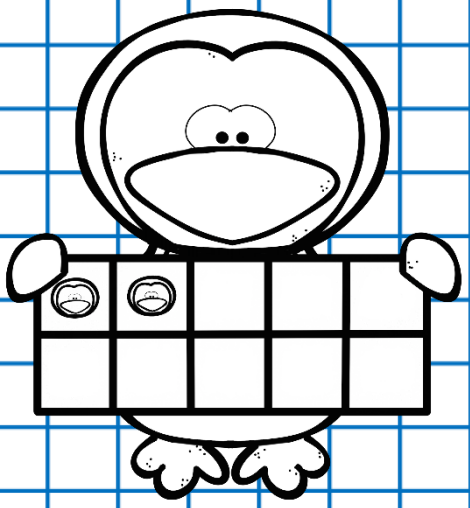

2
3
5

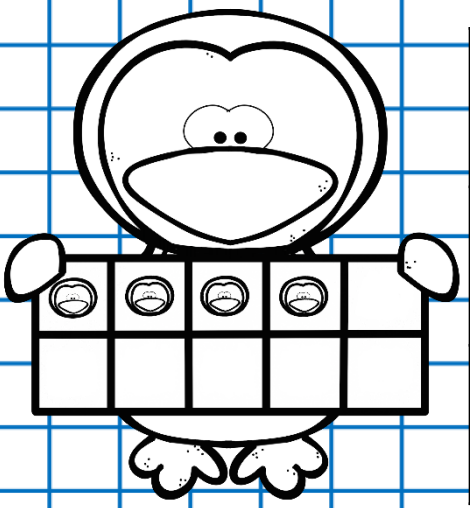

3
2
4

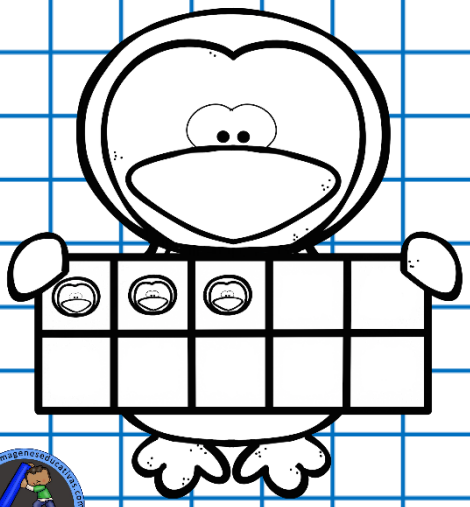

1
0
3

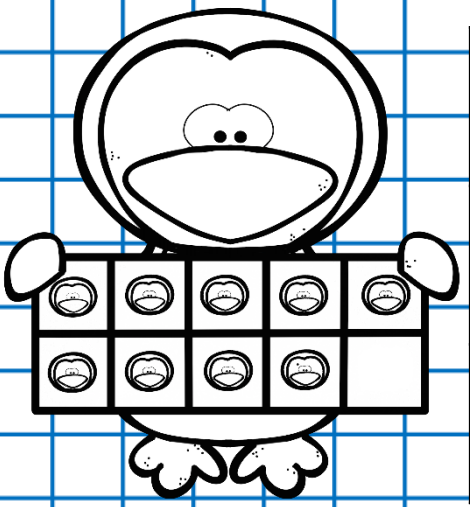

5
9
8

ImágenesEducativas.com

Nombre_____Fecha:_____

By achbio

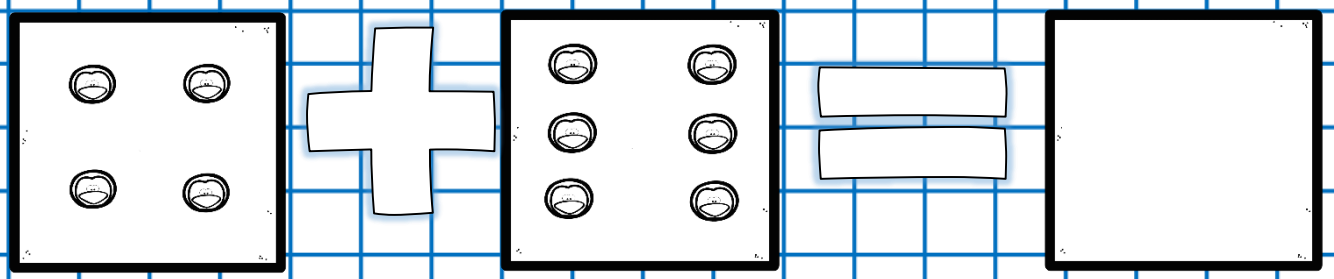

Instrucciones: Suma.

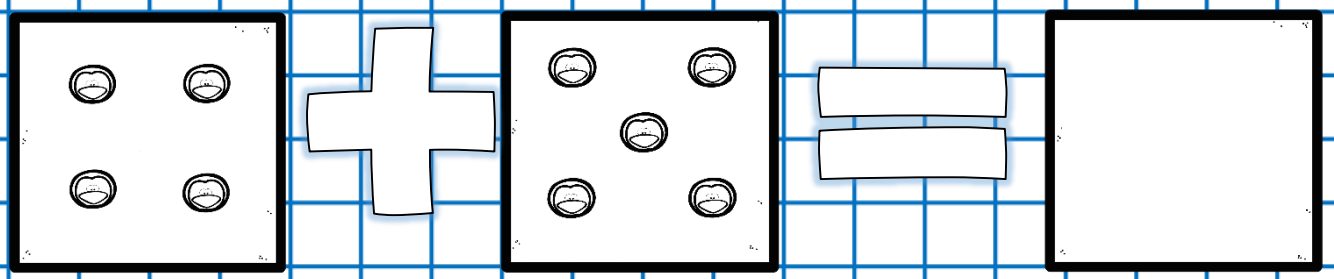

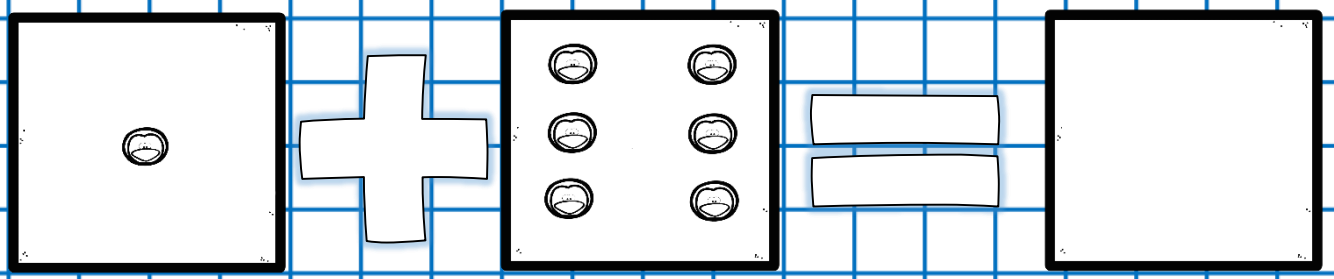

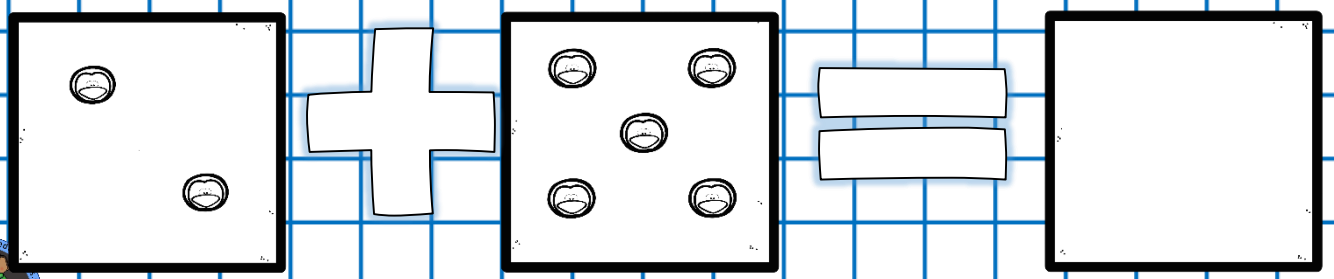

ImágenesEducativas.com

Nombre_____Fecha:_____

By achbio

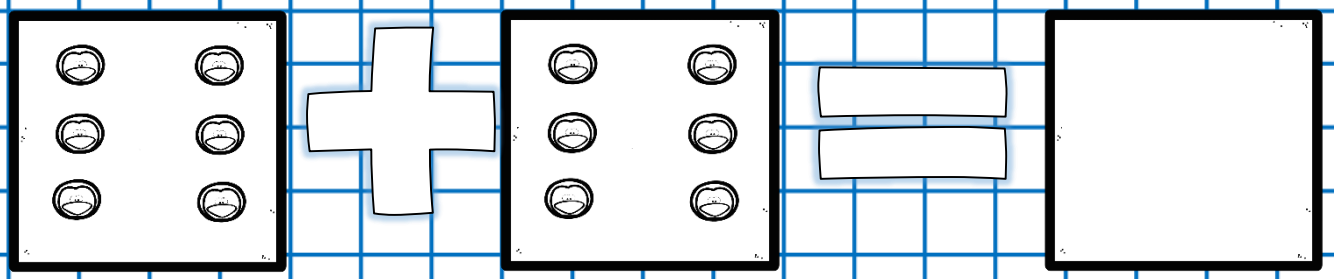

Instrucciones: Suma.

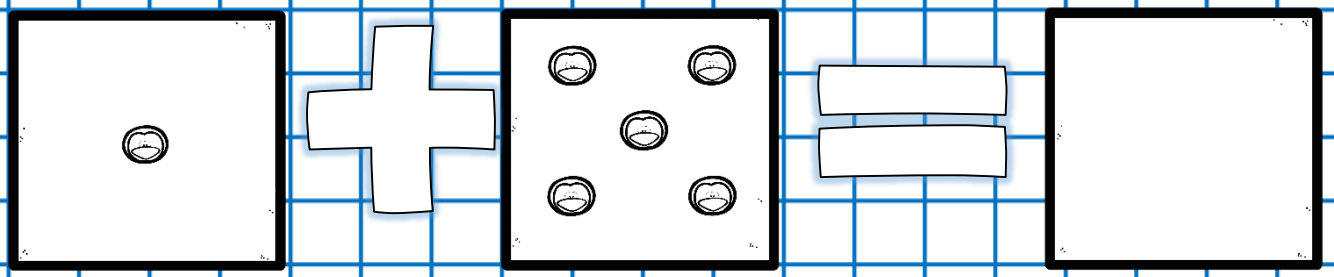

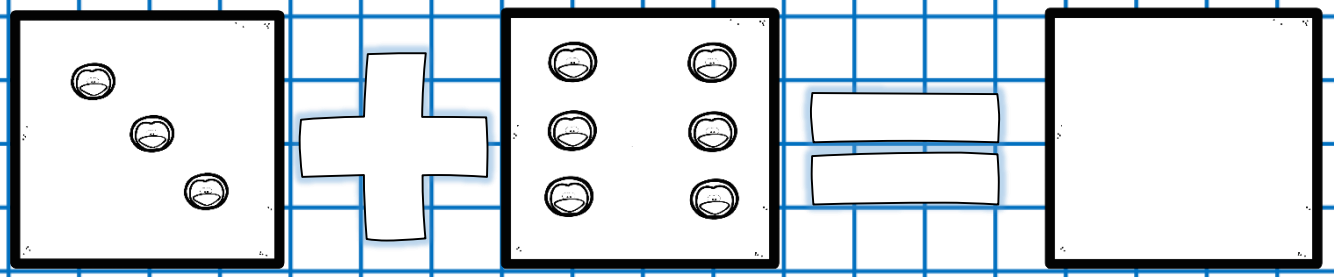

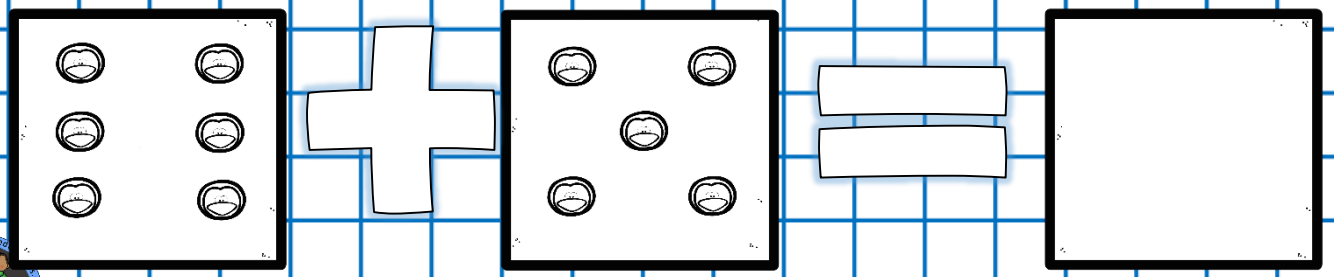

ImágenesEducativas.com

Nombre_____Fecha:_____

By achbio

Instrucciones: Resta.

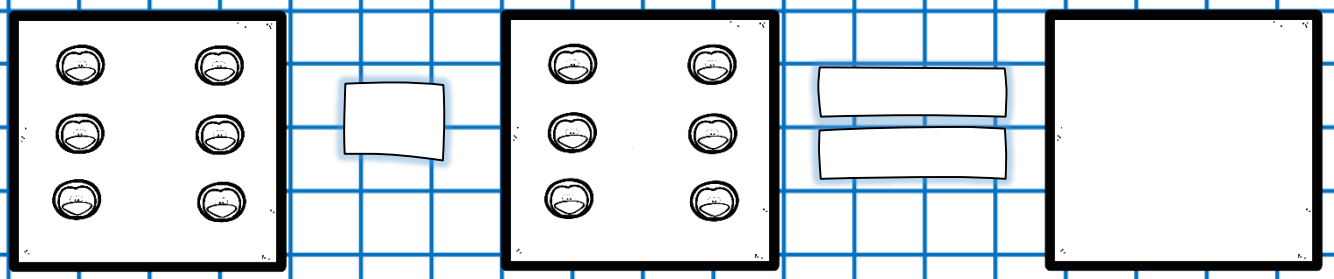

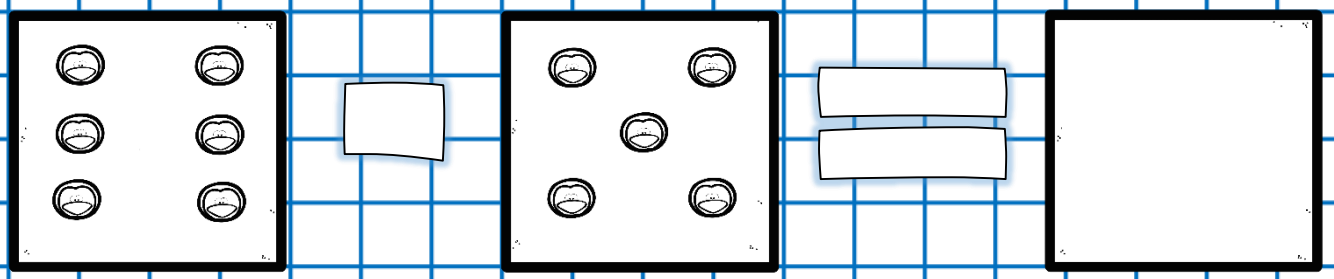

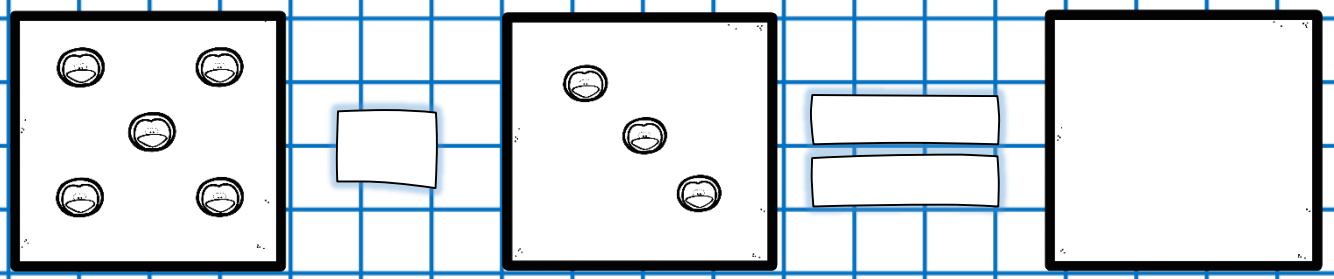

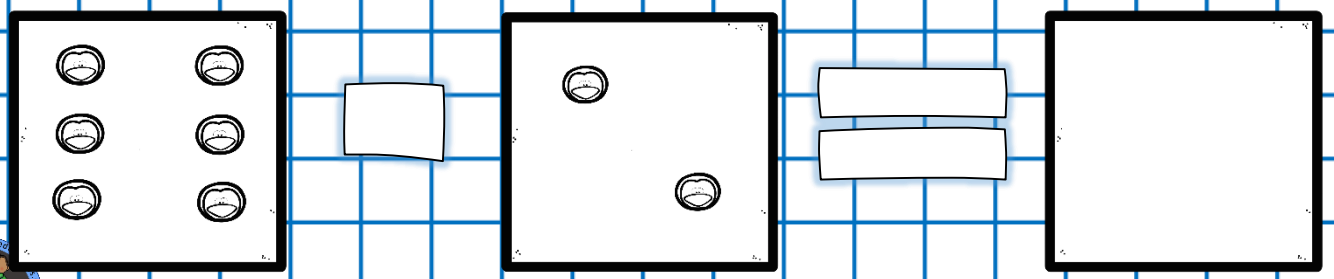

ImágenesEducativas.com

Nombre_____Fecha:_____

By achbio

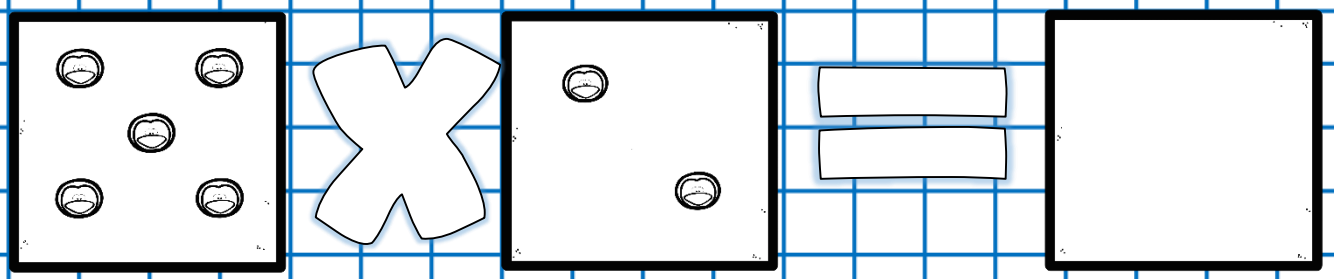

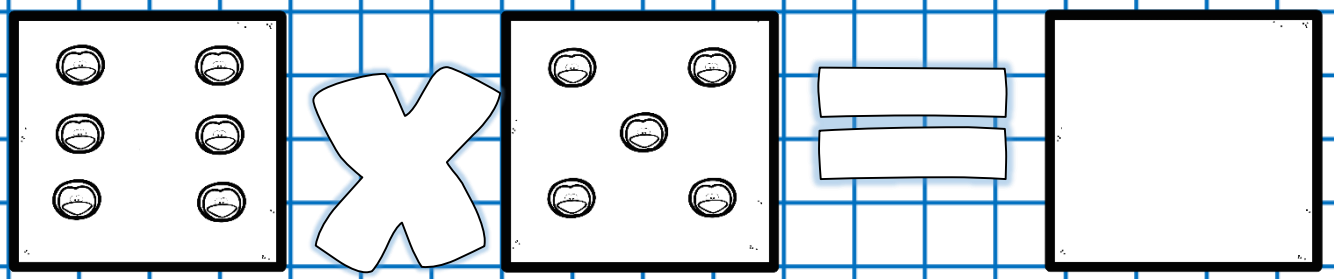

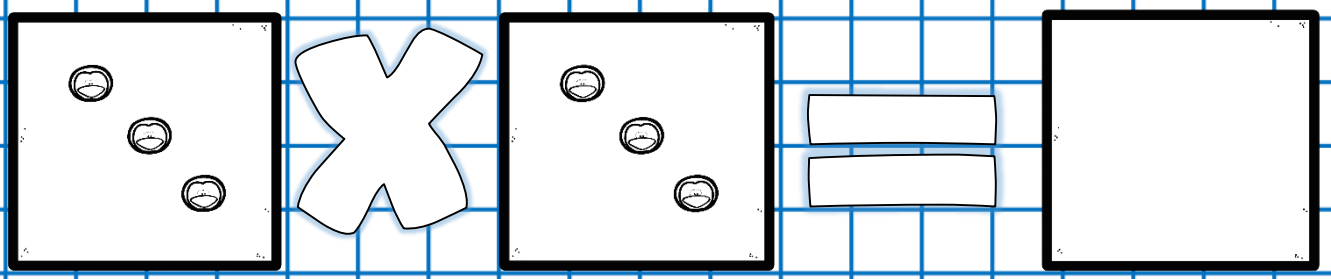

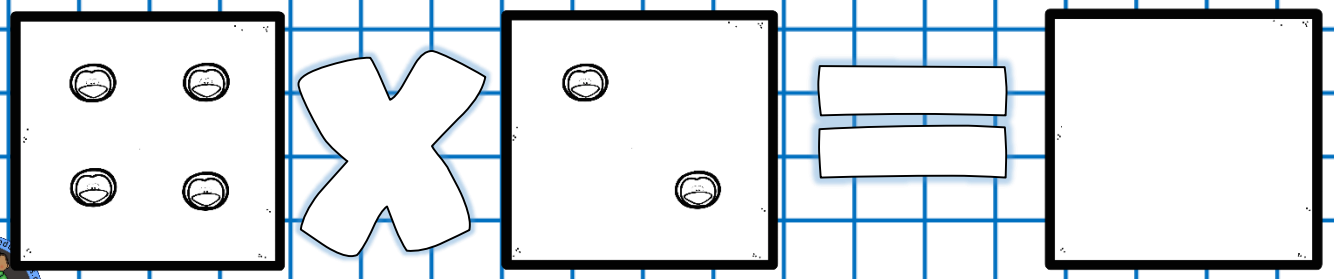

Instrucciones: Multiplica.

ImágenesEducativas.com

Nombre_____Fecha:_____

By acrbio

Instrucciones: repasa.

0	0	0	0
1	1	1	1
2	2	2	2
3	3	3	3

ImágenesEducativas.com

Nombre_____Fecha:_____

By acrbio

Instrucciones: repasa.

4	4	4	4
5	5	5	5
6	6	6	6
7	7	7	7

ImágenesEducativas.com

Nombre_____Fecha:_____

By acrbio

Instrucciones: repasa.

8	8	8	8
9	9	9	9
10	10	11	10
11	11	11	11

ImágenesEducativas.com

Nombre_____Fecha:_____

By achbio

Instrucciones: completa

1		3		5		7		9	
	12		14		16		18		20
	22		24		26		28		
31		33		35		37		39	
41		43		45		47		49	50
	52		54		56		58		60
61		63		65		67		69	
	72		74		76		78		80
81		83		85		87		89	
91		93		95		97		99	

ImágenesEducativas.com

Nombre_____Fecha:_____

By acrbio

Instrucciones: completa

1		3	4		6	7		9	10
	12		14	15		17	18		20
21		23	24		26	27	28		30
31		33		35		37		39	40
41	42		44			47	48	49	
51				55	56		58	59	
61	62		64	65			68	69	70
71	72	73		75				79	80
	82	83	84		86	87		89	
91	92				96				100

ImágenesEducativas.com

Nombre_____Fecha:_____

By achbio

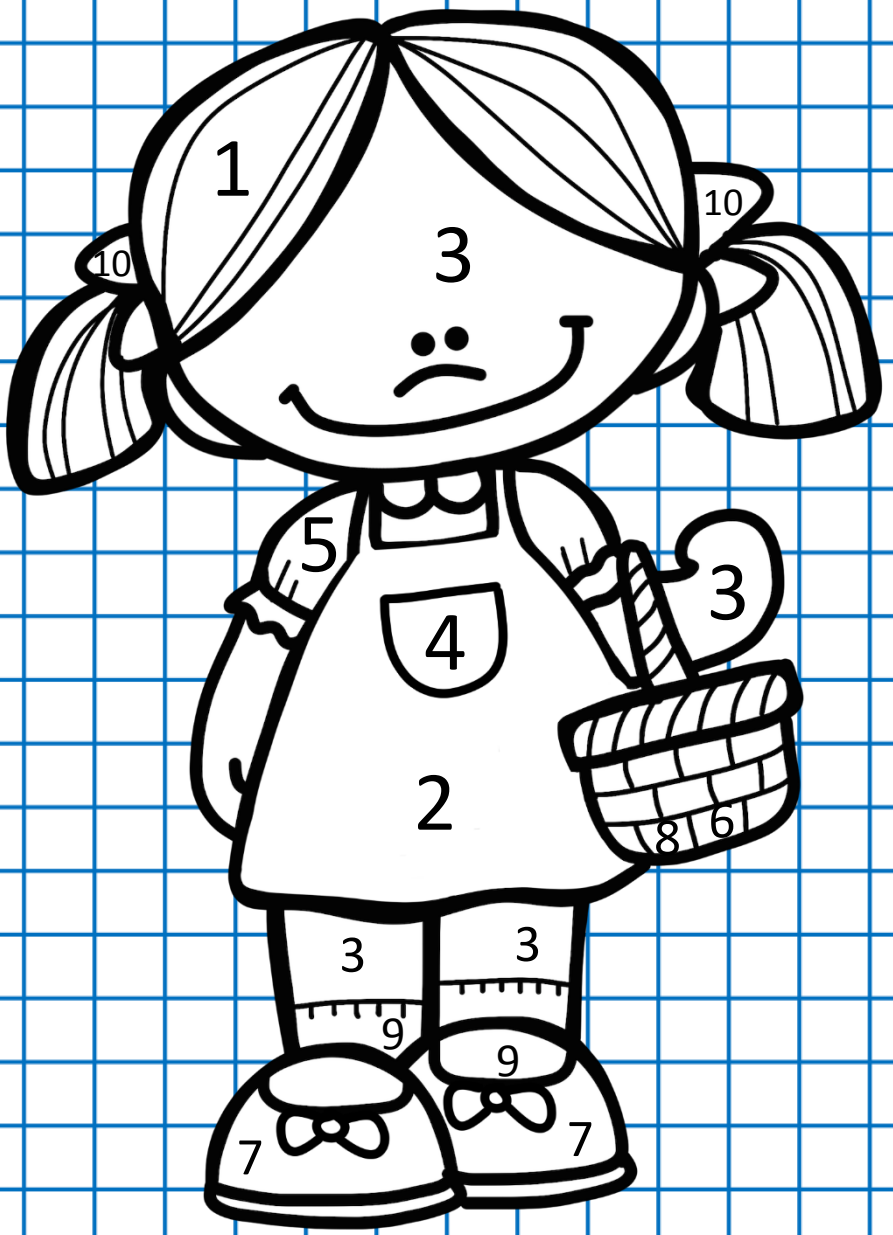

Instrucciones: colorea el resultado de la multiplicaciones según el código.

1x1	1x2	1x3	1x4	1x5
1x6	1x7	1x8	1x9	1x10

ImágenesEducativas.com

PENSAMIENTO MATEMÁTICO

By acrbio

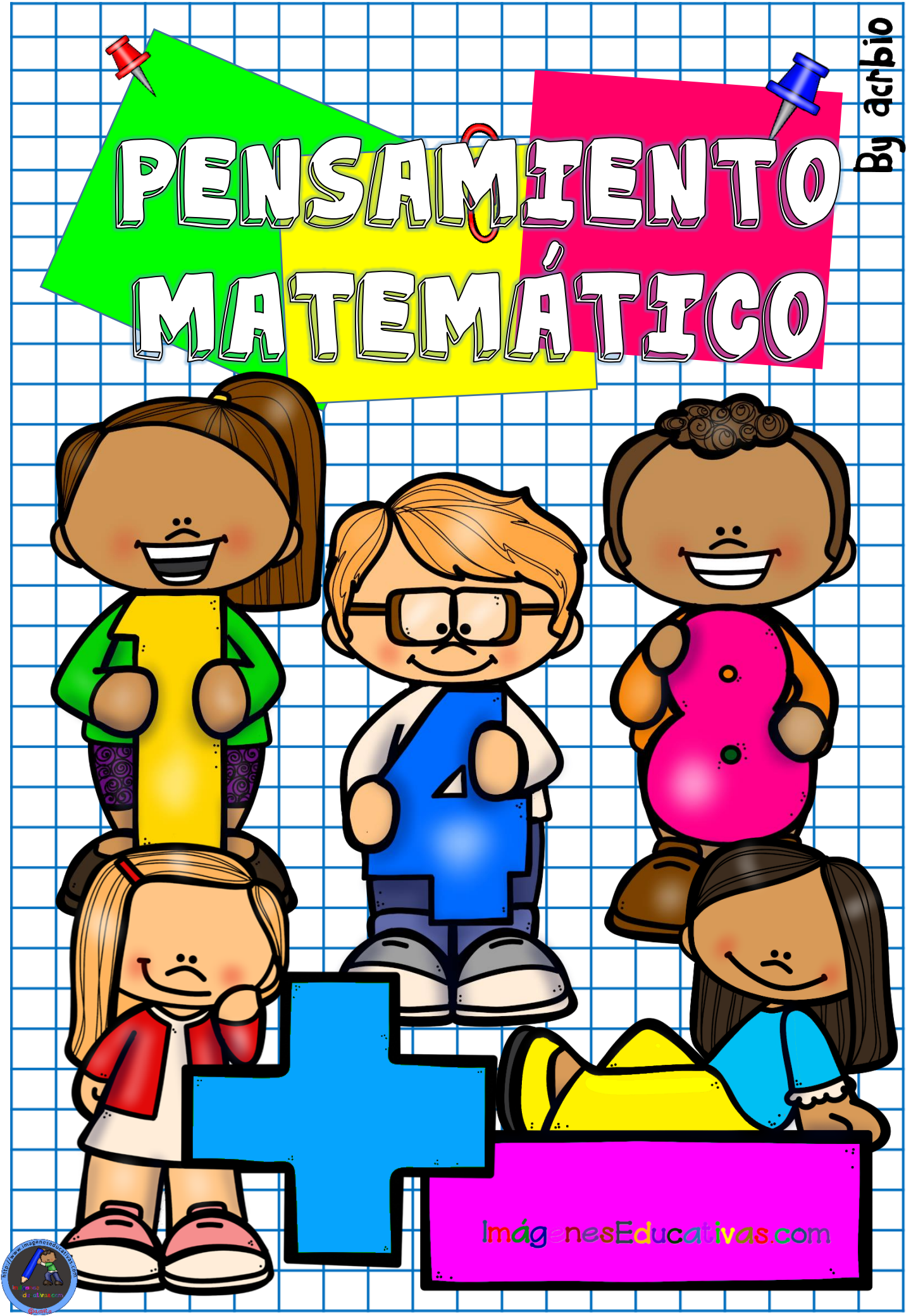