FRACCIONES

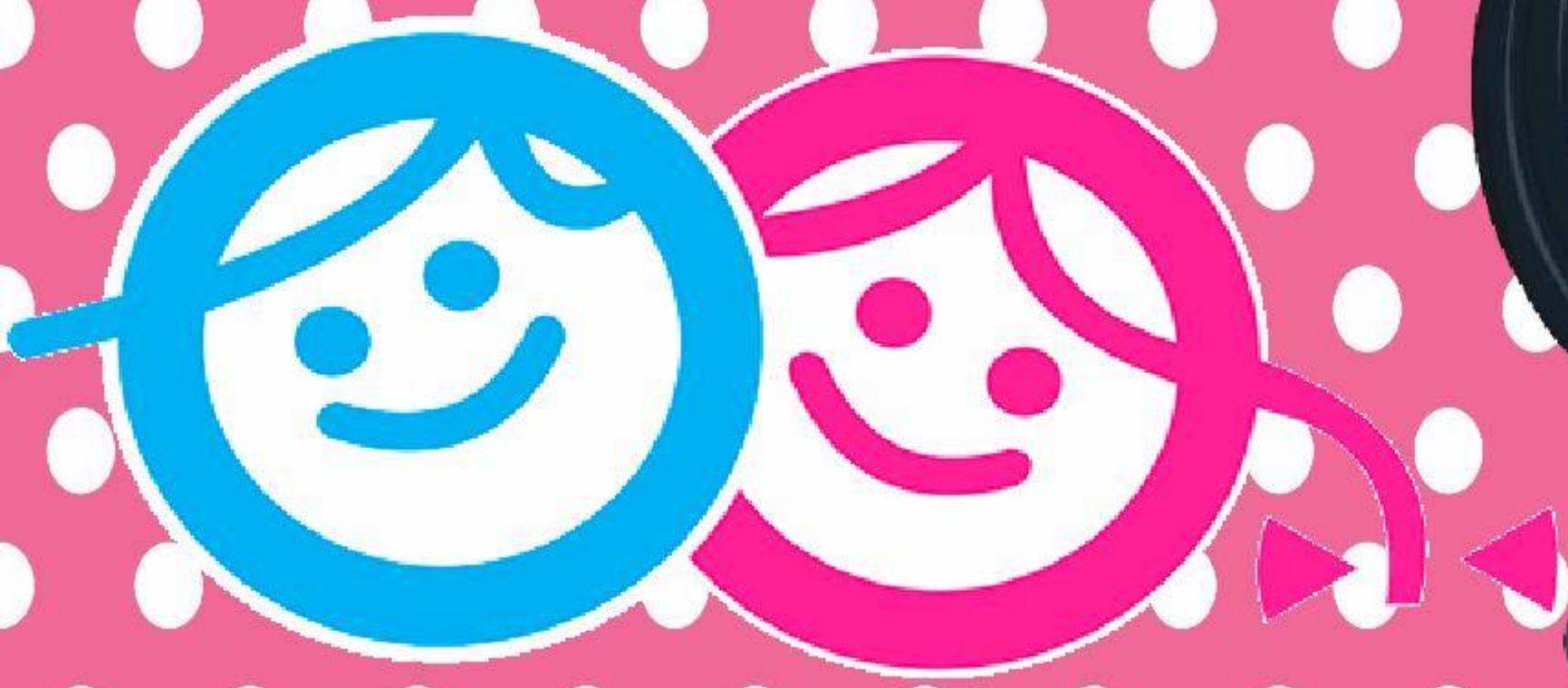

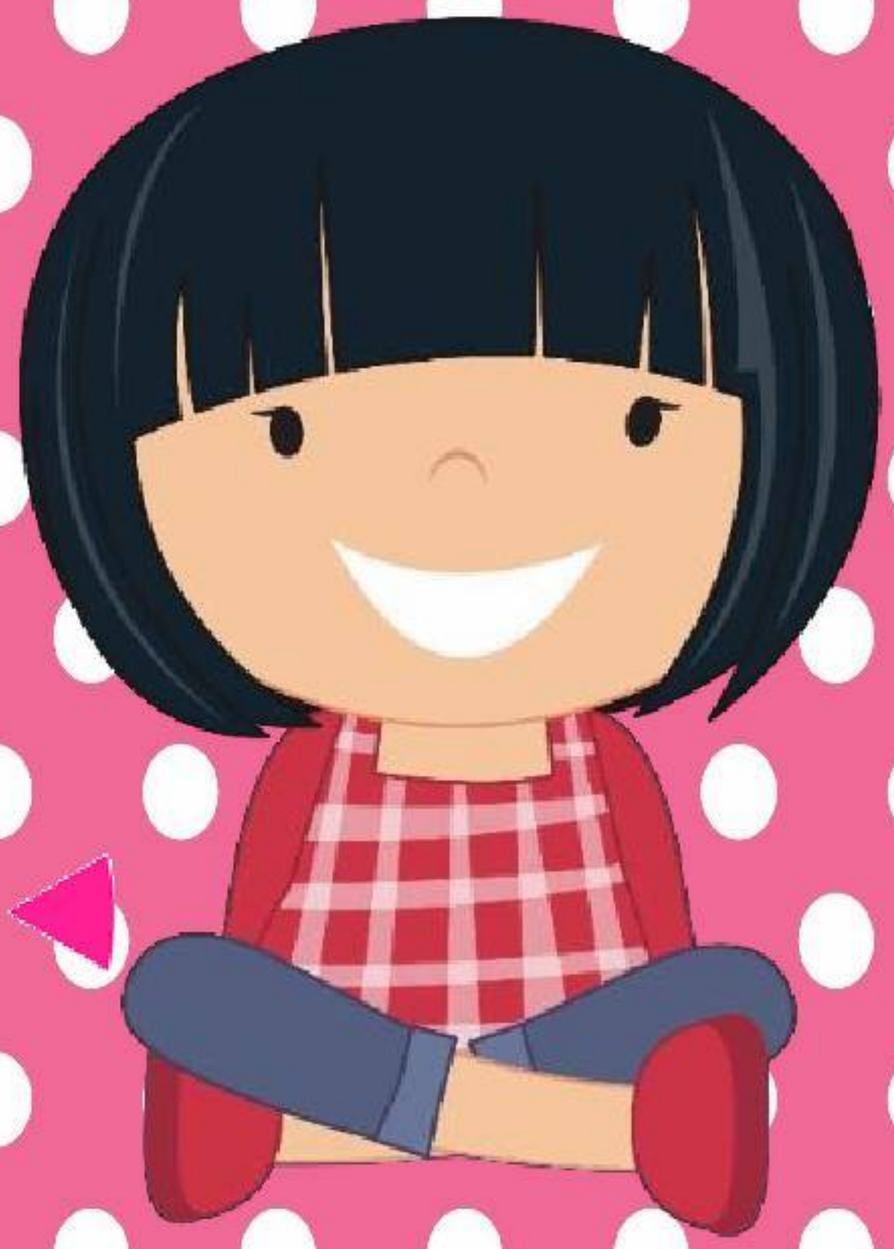

ChannelKIDS
innovando en un clic

Diseñado por “Profr. J. Jesús Pérez Martínez”, para zonaclicmexico

Rediseñado por CHANNELKIDS.COM

ESCRIBE EL NOMBRE DE LAS FRACCIONES

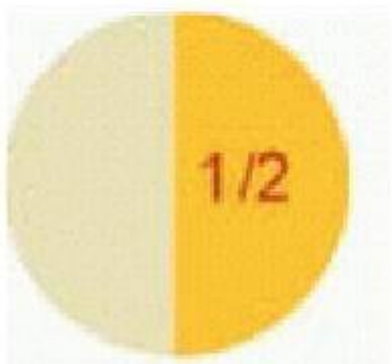

1/2

_____

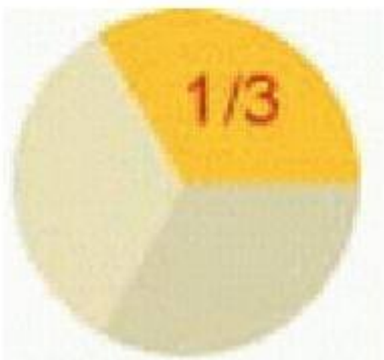

1/3

_____

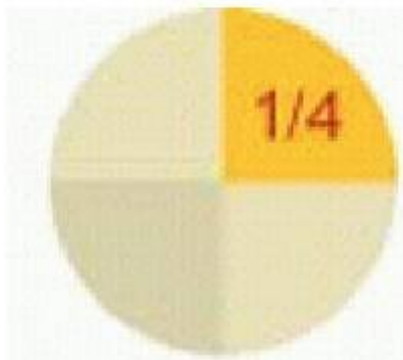

1/4

_____

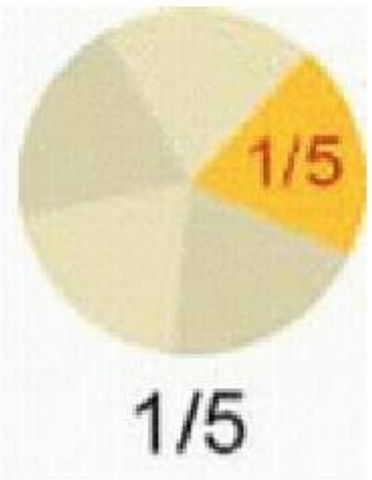

1/5

_____

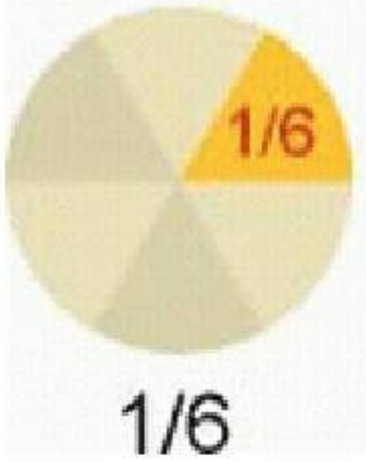

1/6

_____

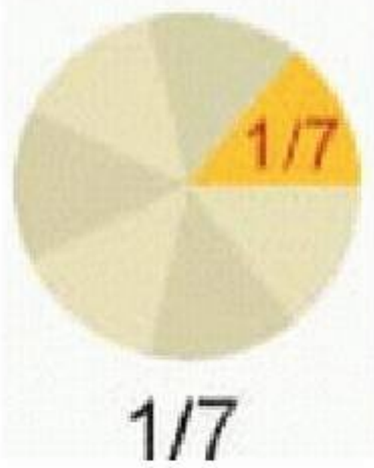

1/7

_____

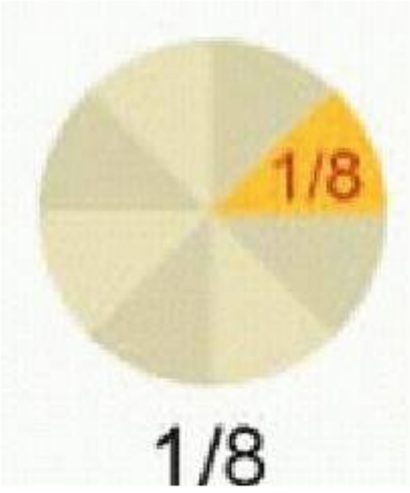

1/8

_____

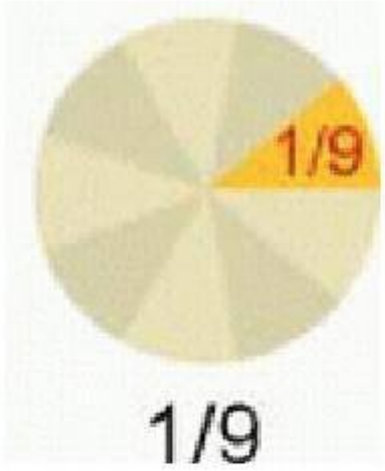

1/9

_____

ENCUENTRA EL NOMBRE DE 8 FRACCIONES

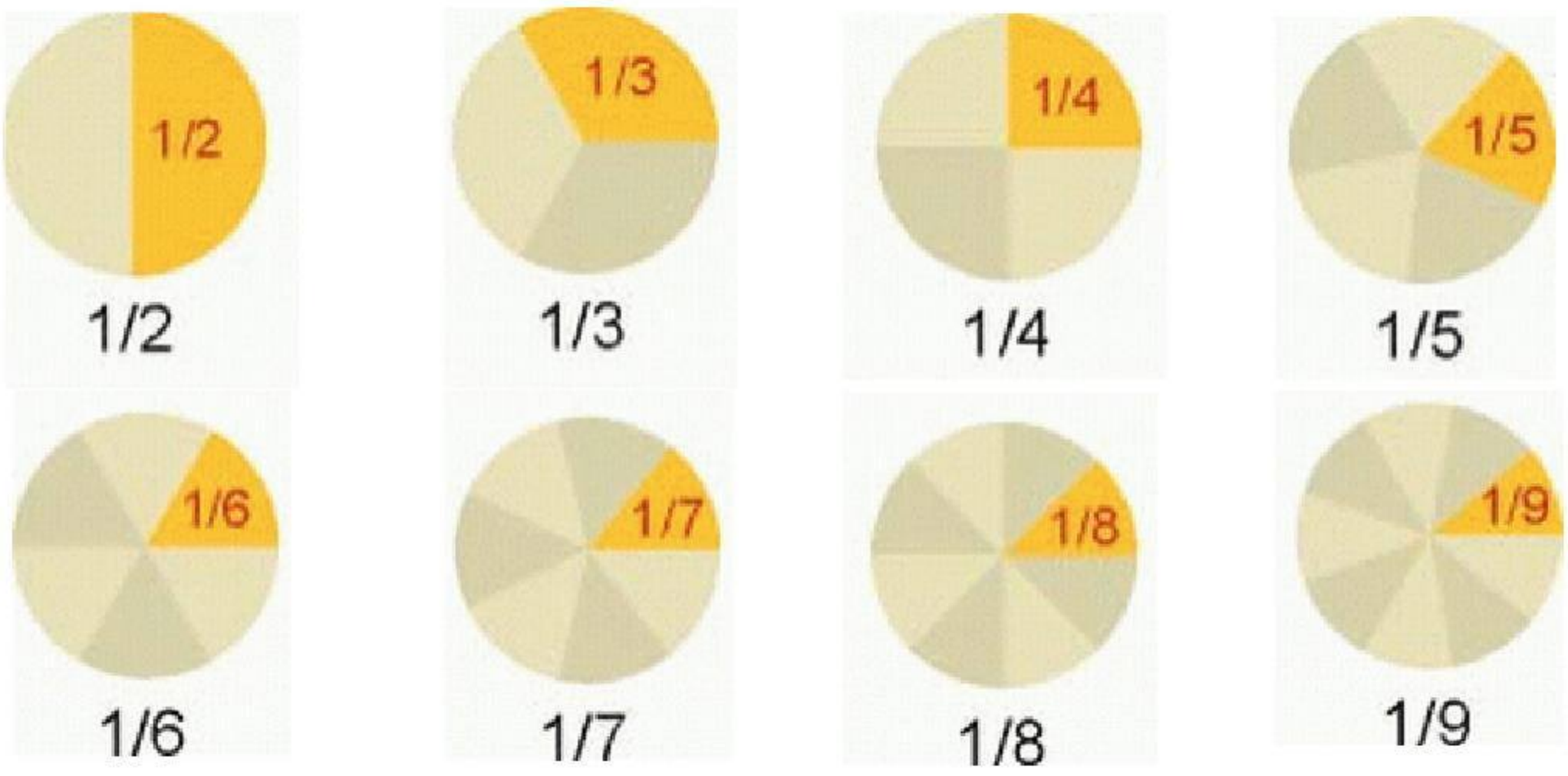

M	S	H	Z	C	D	C	W	A	P	E	I	S
T	E	R	C	I	O	H	A	X	Z	S	O	E
M	C	D	P	D	M	W	N	R	Z	I	V	X
T	Q	U	I	N	T	O	P	W	Z	D	A	T
H	R	Y	F	O	T	R	A	U	C	D	T	O
D	S	E	P	T	I	M	O	H	U	I	C	R
R	X	X	L	J	Z	N	O	V	E	N	O	N

COLOCA EL SIGNO DE MAYOR O MENOR A LA FRACCION QUE LE CORRESPONDE

1/2 _____ 1/7	1/5 _____ 1/9	1/3 _____ 1/9
1/4 _____ 1/7	1/4 _____ 1/8	1/2 _____ 1/3
1/4 _____ 1/2	1/5 _____ 1/3	1/7 _____ 1/6

>
<

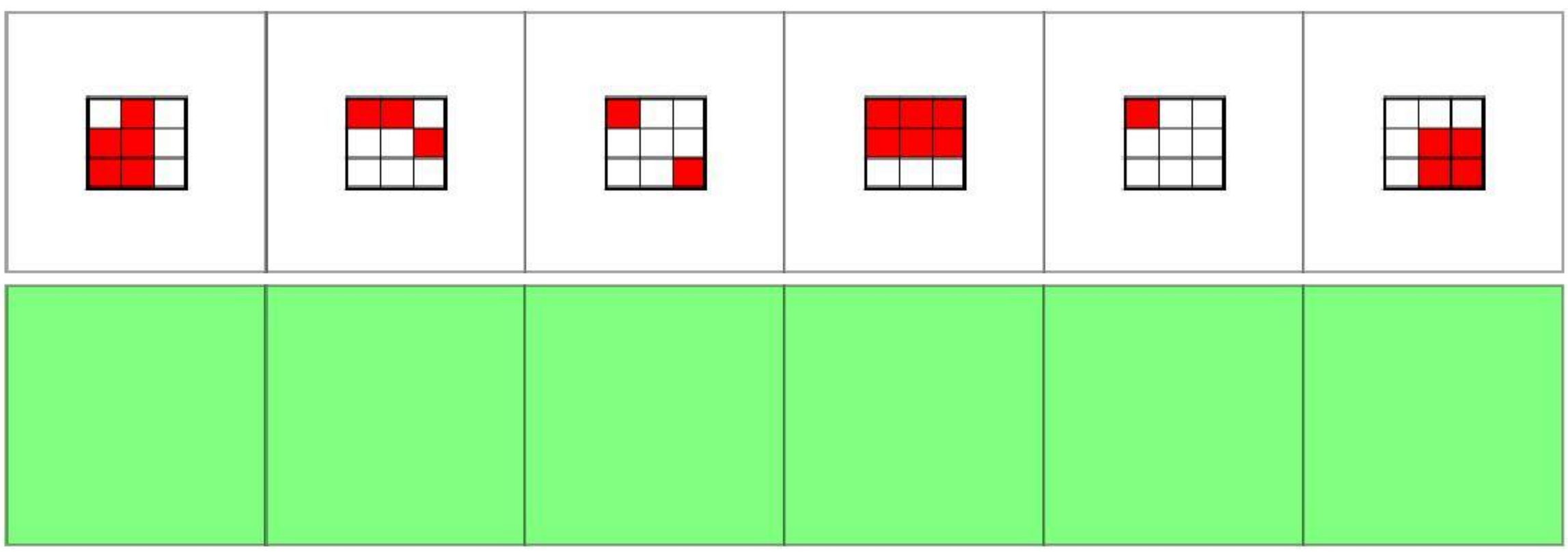

COLOCA DE MENOR A MAYOR

COLOCA DE MENOR A MAYOR

$\frac{4}{9}$	$\frac{6}{9}$	$\frac{2}{9}$	$\frac{5}{9}$	$\frac{3}{9}$	$\frac{1}{9}$

COLOCA LA FRACCION DE CORRESPONDE

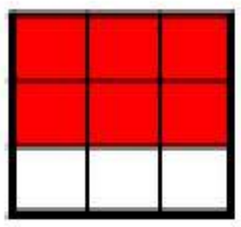		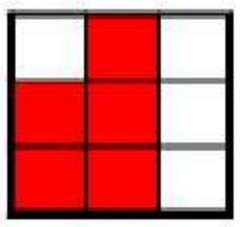		$\frac{5}{9}$	$\frac{4}{9}$
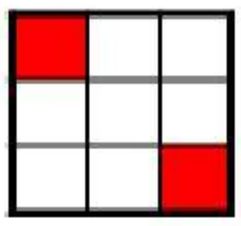		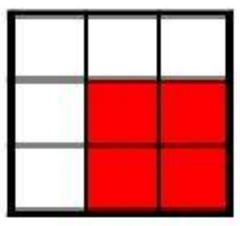		$\frac{3}{9}$	$\frac{2}{9}$
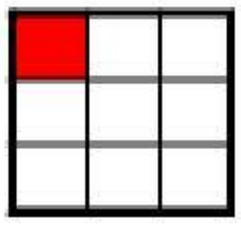		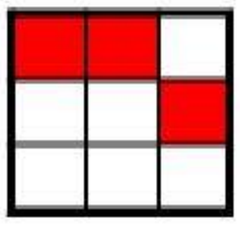		$\frac{6}{9}$	$\frac{1}{9}$