Nombre_____fecha_____

Sumas con serpientes

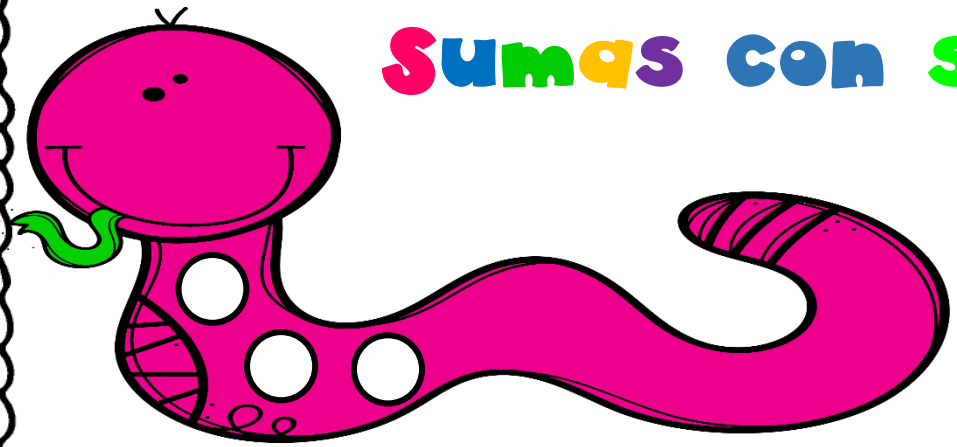

3 + ☐ = 8

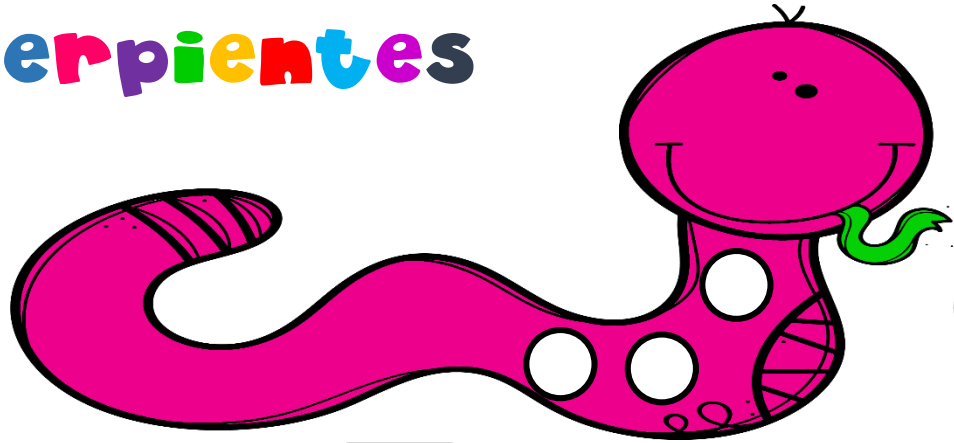

3 + ☐ = 5

Imágenes Educativas.com

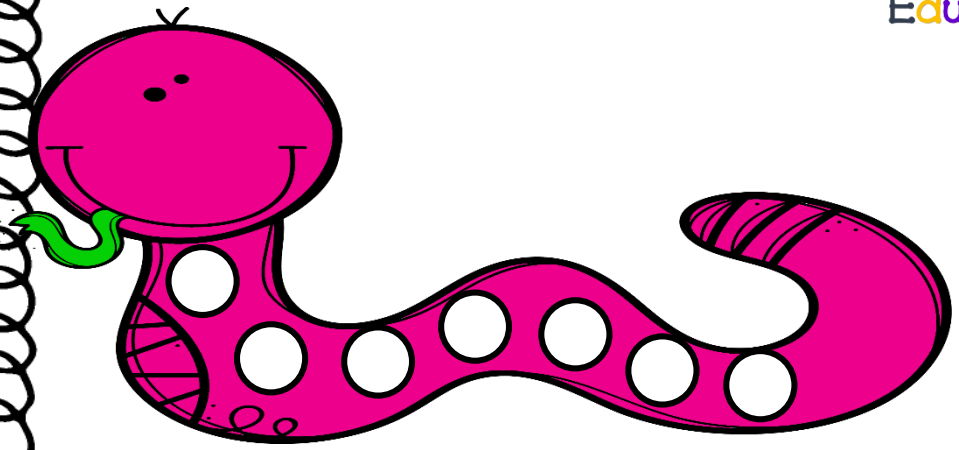

7 + ☐ = 9

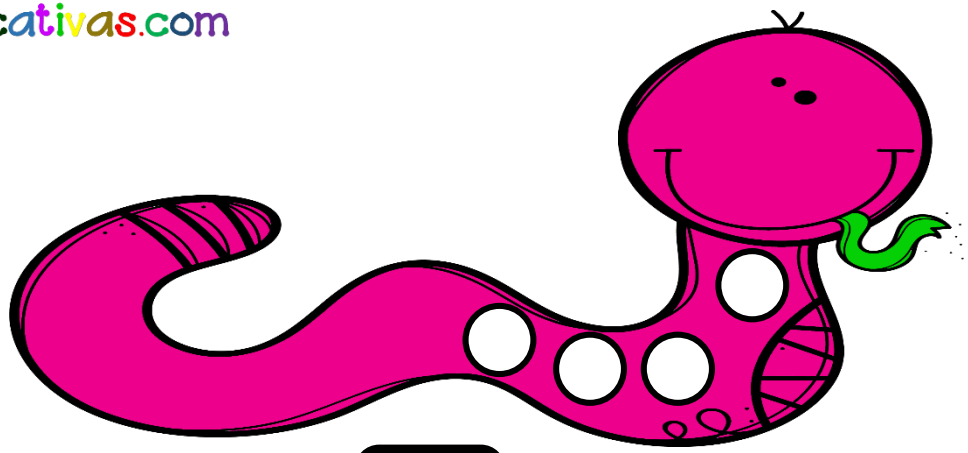

4 + ☐ = 6

http://www.imageneseducativas.com/

Nombre_____fecha_____

Sumas con serpientes

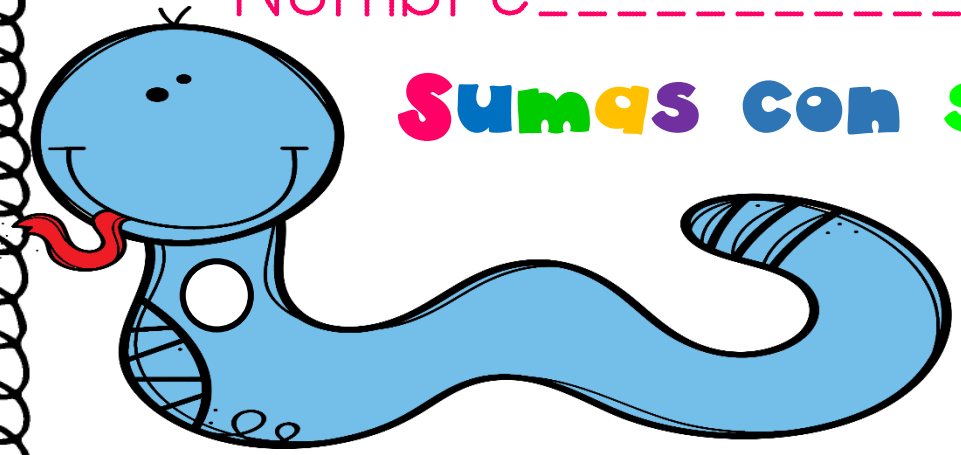

1 + ☐ = 8

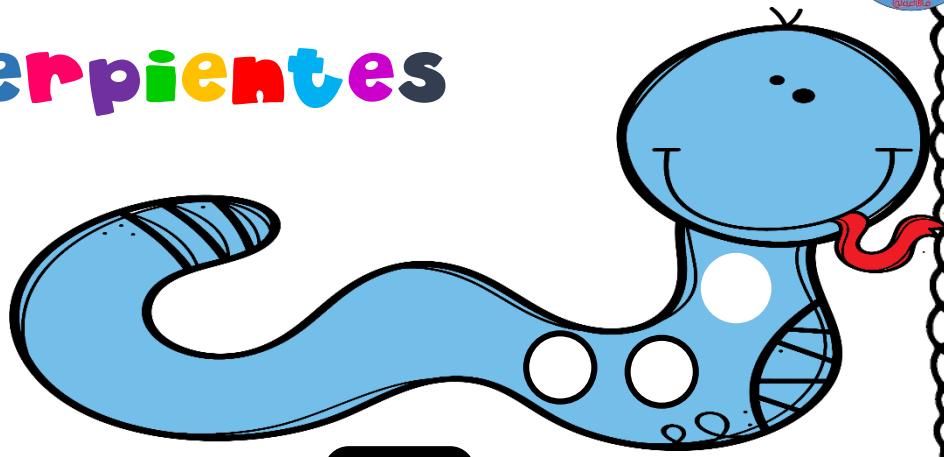

3 + ☐ = 7

Imágenes Educativas.com

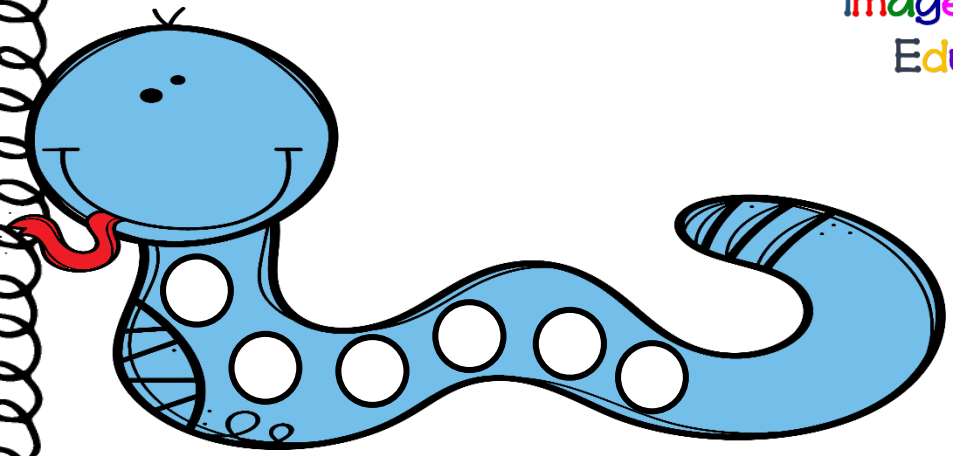

6 + ☐ = 8

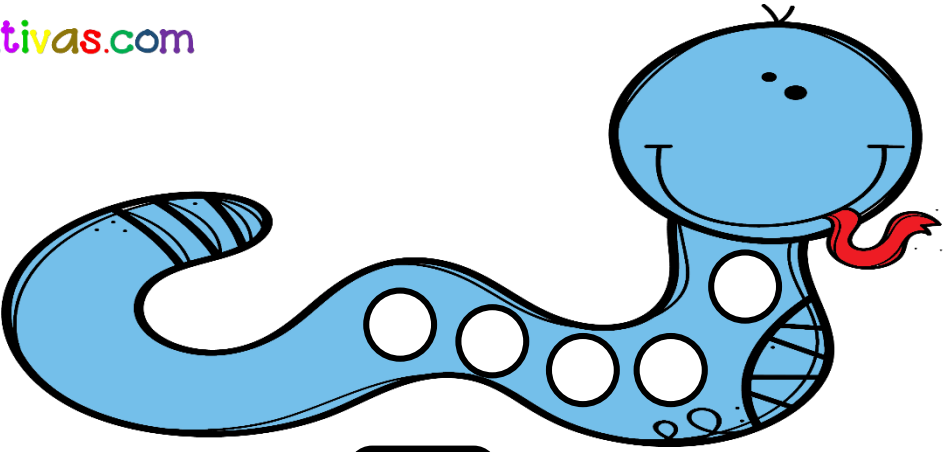

5 + ☐ = 9

Nombre_____fecha_____

Sumas con serpientes

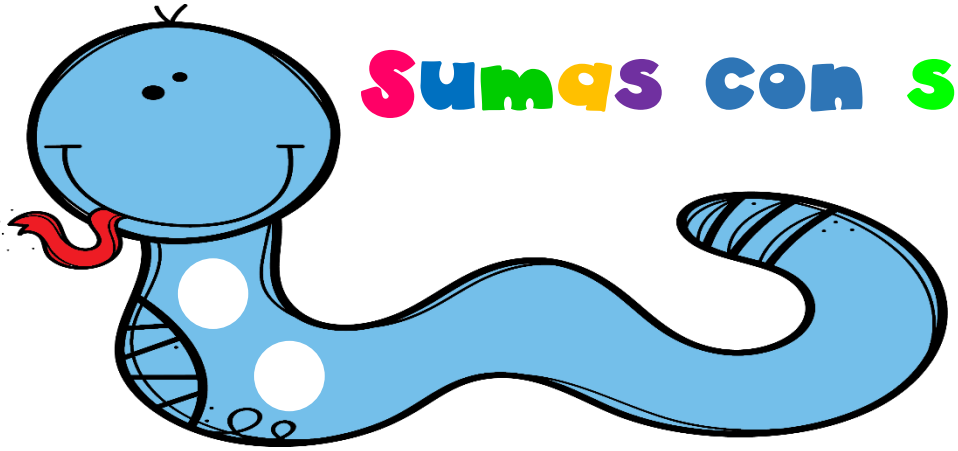

2 + ☐ = 8

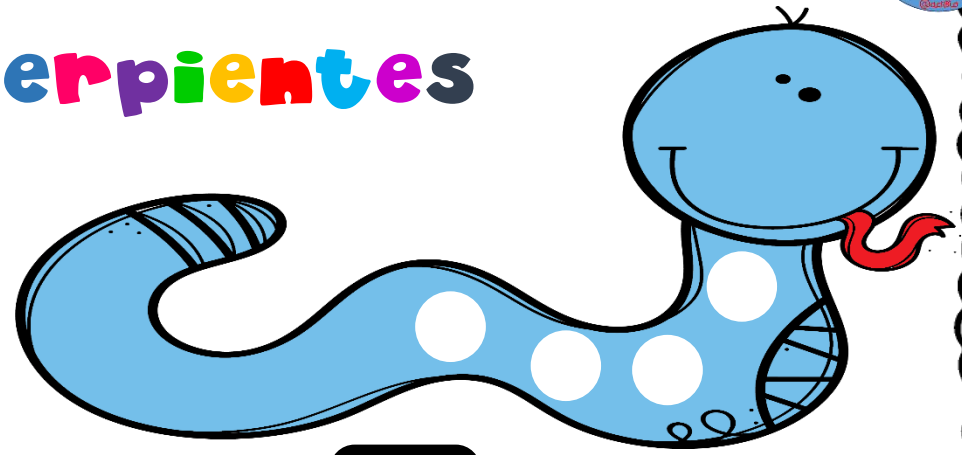

4 + ☐ = 7

Imágenes Educativas.com

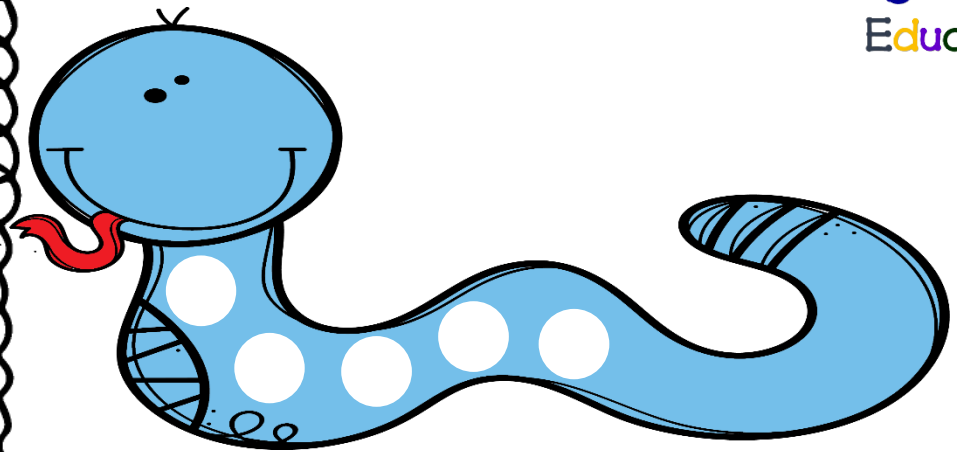

5 + ☐ = 8

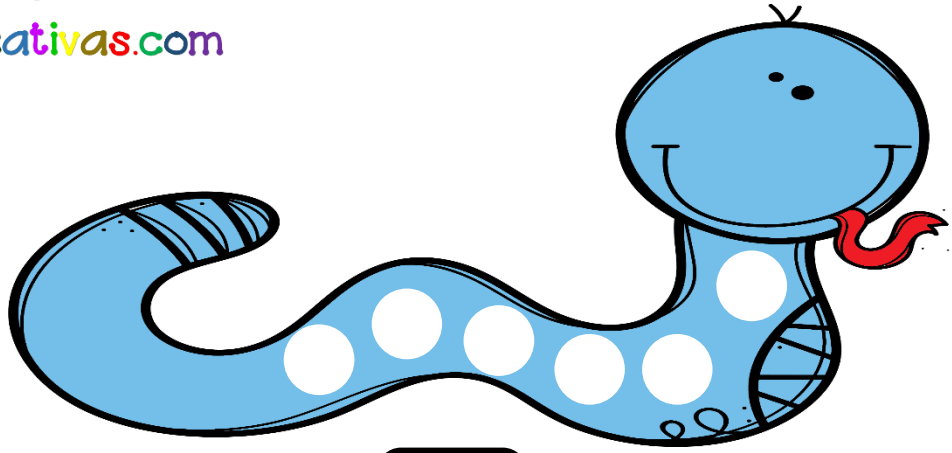

6 + ☐ = 9

http://www.imageneseducativas.com/

Nombre_____fecha_____

Sumas con serpientes

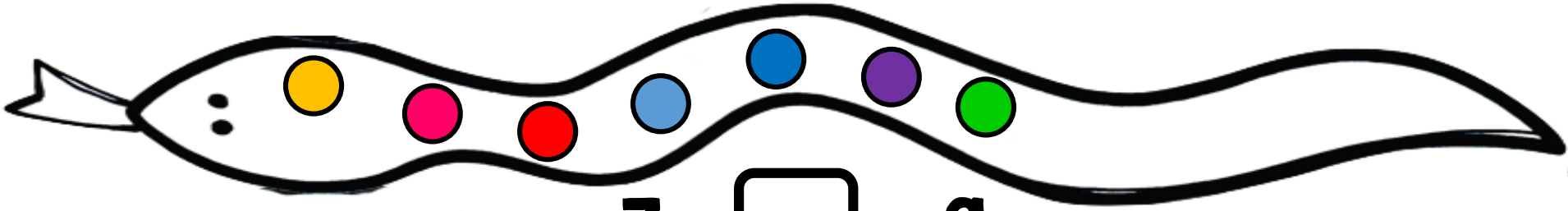

7 + ☐ = 9

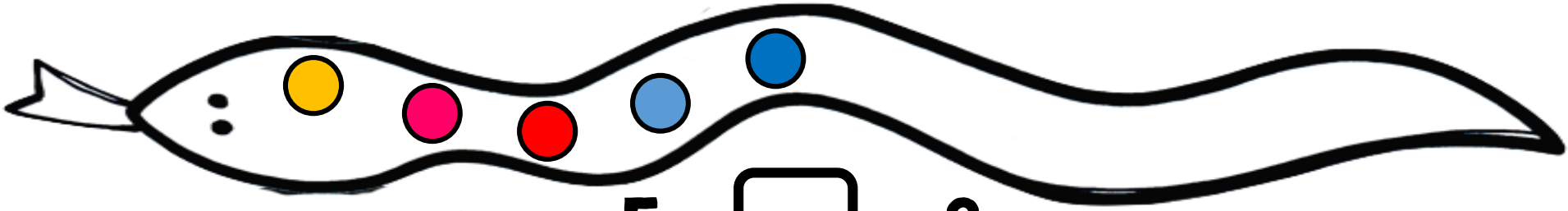

5 + ☐ = 8

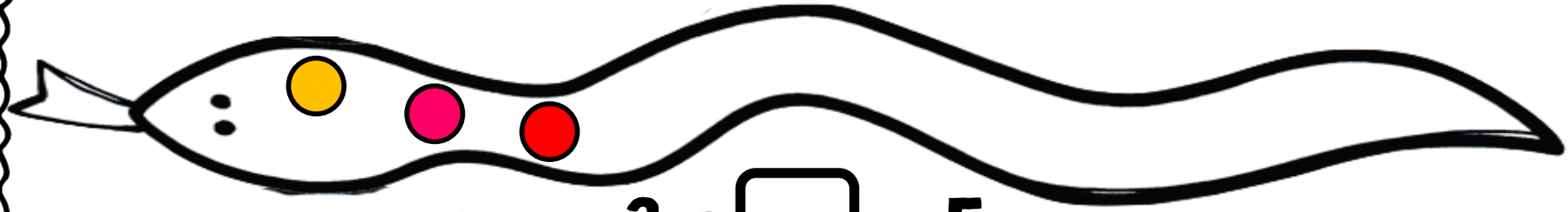

3 + ☐ = 5

Imágenes Educativas.com

http://www.imageneseducativas.com/

Nombre_____fecha_____

Sumas con serpientes

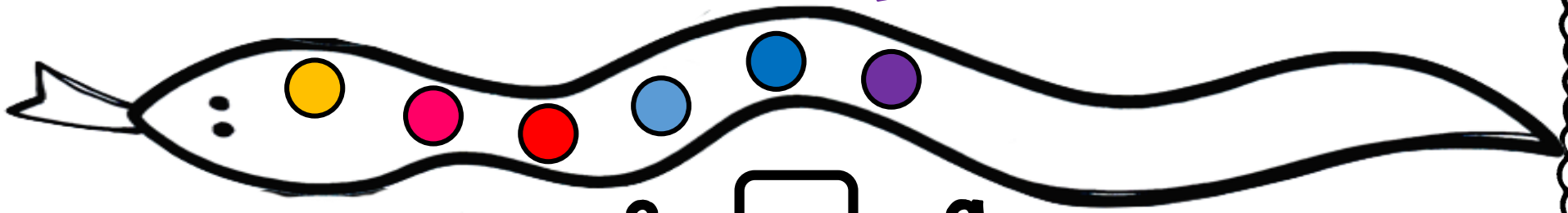

8 + ☐ = 9

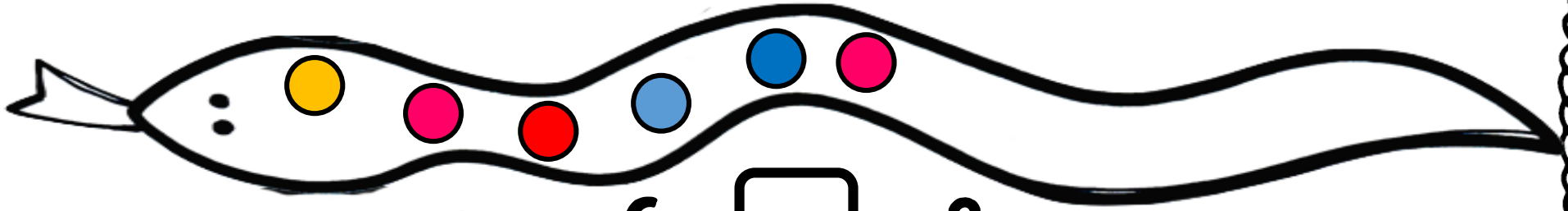

6 + ☐ = 8

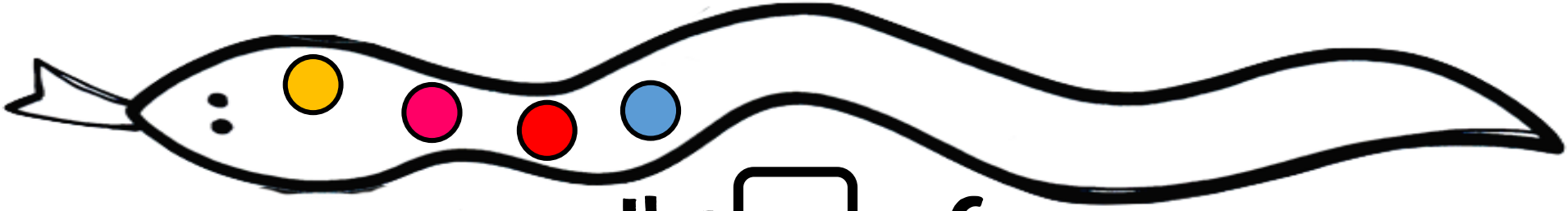

4 + ☐ = 6

Imágenes Educativas.com

http://www.imageneseducativas.com/