# 1 CUADERNOS MATEMÁTICOS

ImágenesEducativas.com

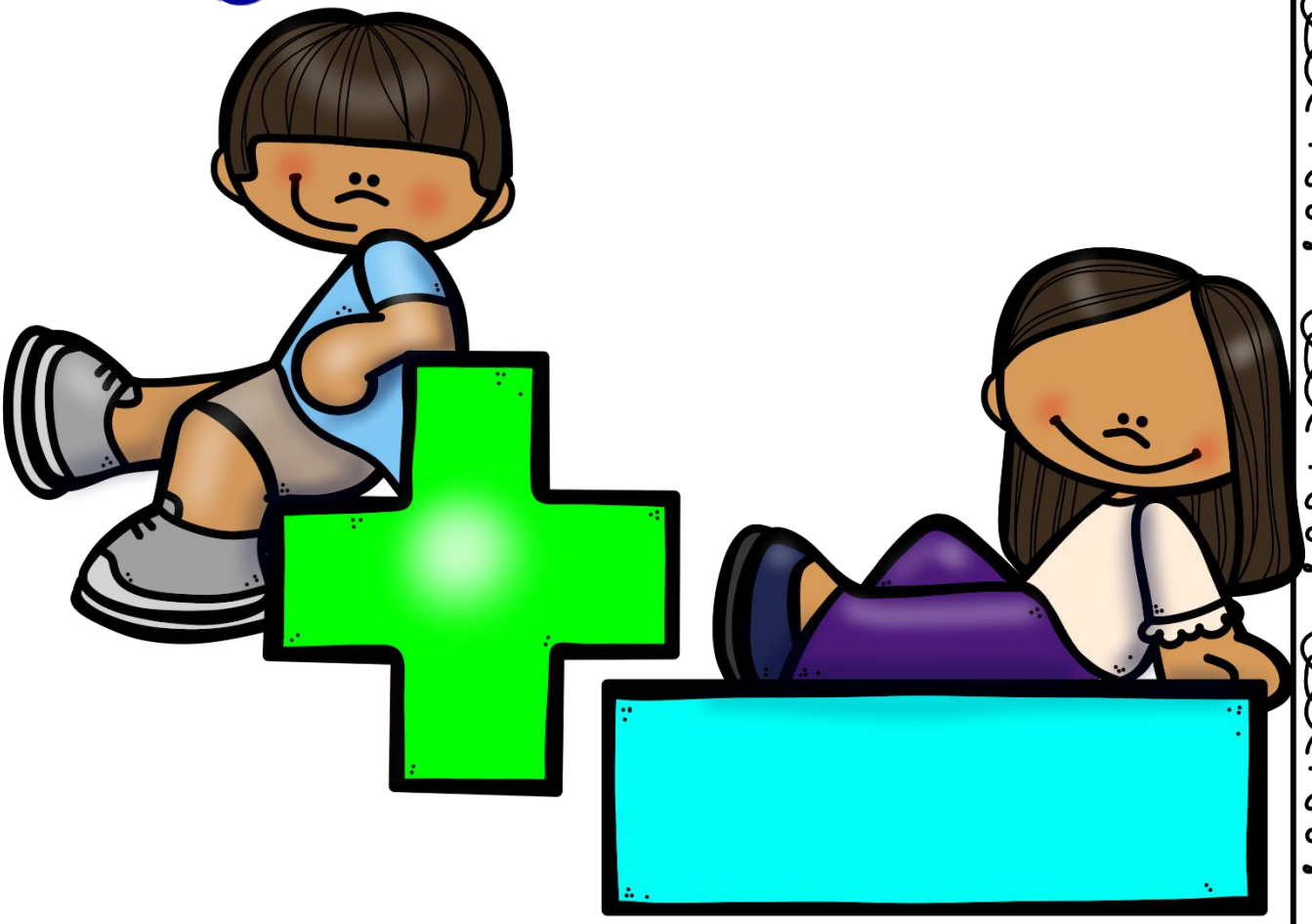

## Educación Primaria

# SUMAS Y RESTAS

Nombre.....

# CUADERNOS

## ImágenesEducativas.com

Este cuaderno pretende ser un apoyo y un refuerzo para alumnos de educación infantil y primaria, su principal objetivo es ayudar tanto a maestros y maestras como a padres y madres, en su labor diaria con los niños y niñas, en la escuela y en la casa .

## Recomendaciones.

- Se recomienda hacer el cuaderno en orden.
- Preparar un lugar adecuado para el trabajo.
- Realizar las operaciones a lápiz para poder corregir o borrar.
- Guiar al niño a lo largo de las actividades, respetando sus tiempos de trabajo, creatividad e imaginación.
- Por último este cuaderno esta elaborado con mucho cariño y desde el respeto por el trabajo que todos los maestros, maestras, realizan en clase con sus alumnos/as.
- Gracias por vuestro apoyo y fidelidad.

ImágenesEducativas.com

# Sumas.

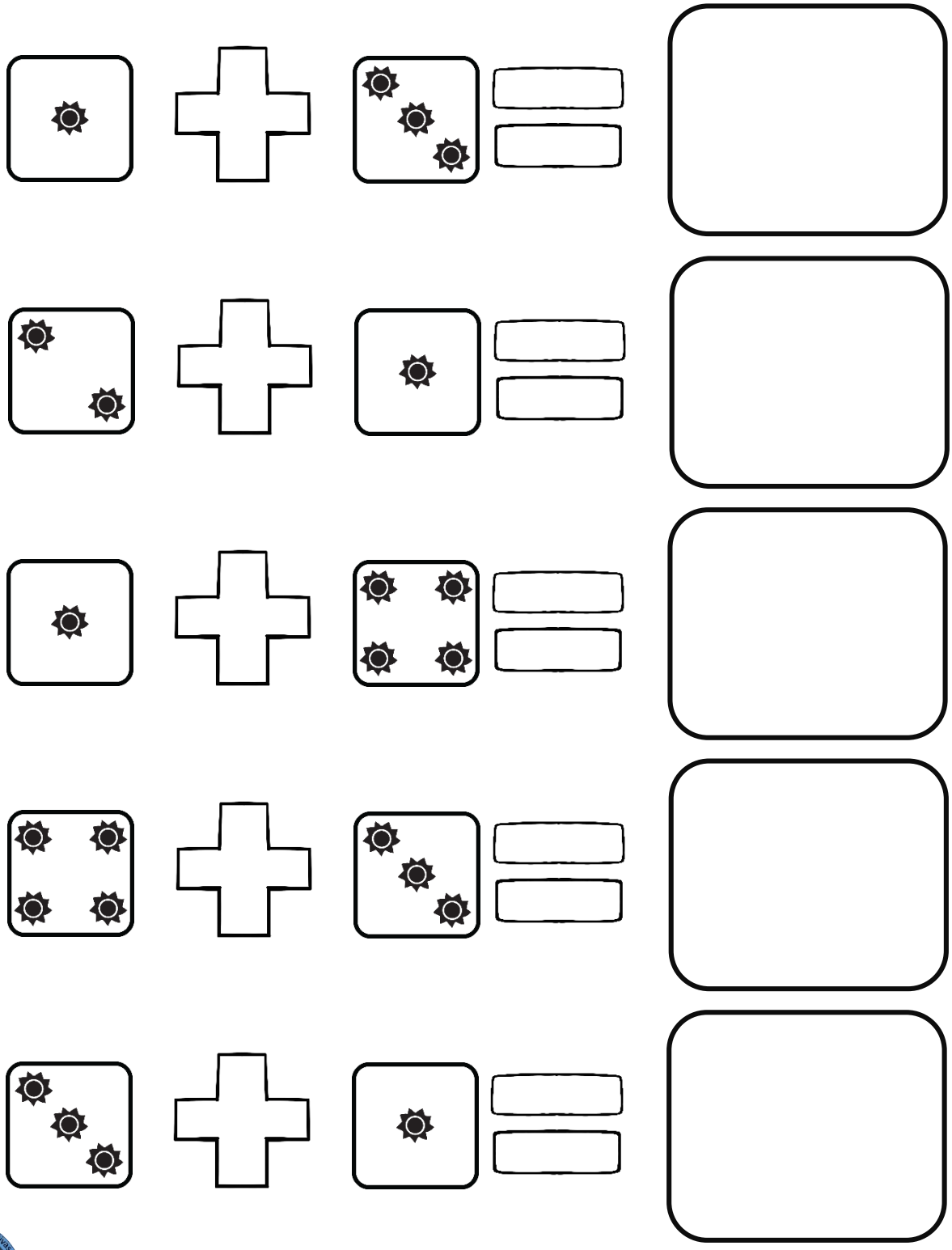

## Realiza las siguientes operaciones

http://www.imagenes educativas.com

ImágenesEducativas.com

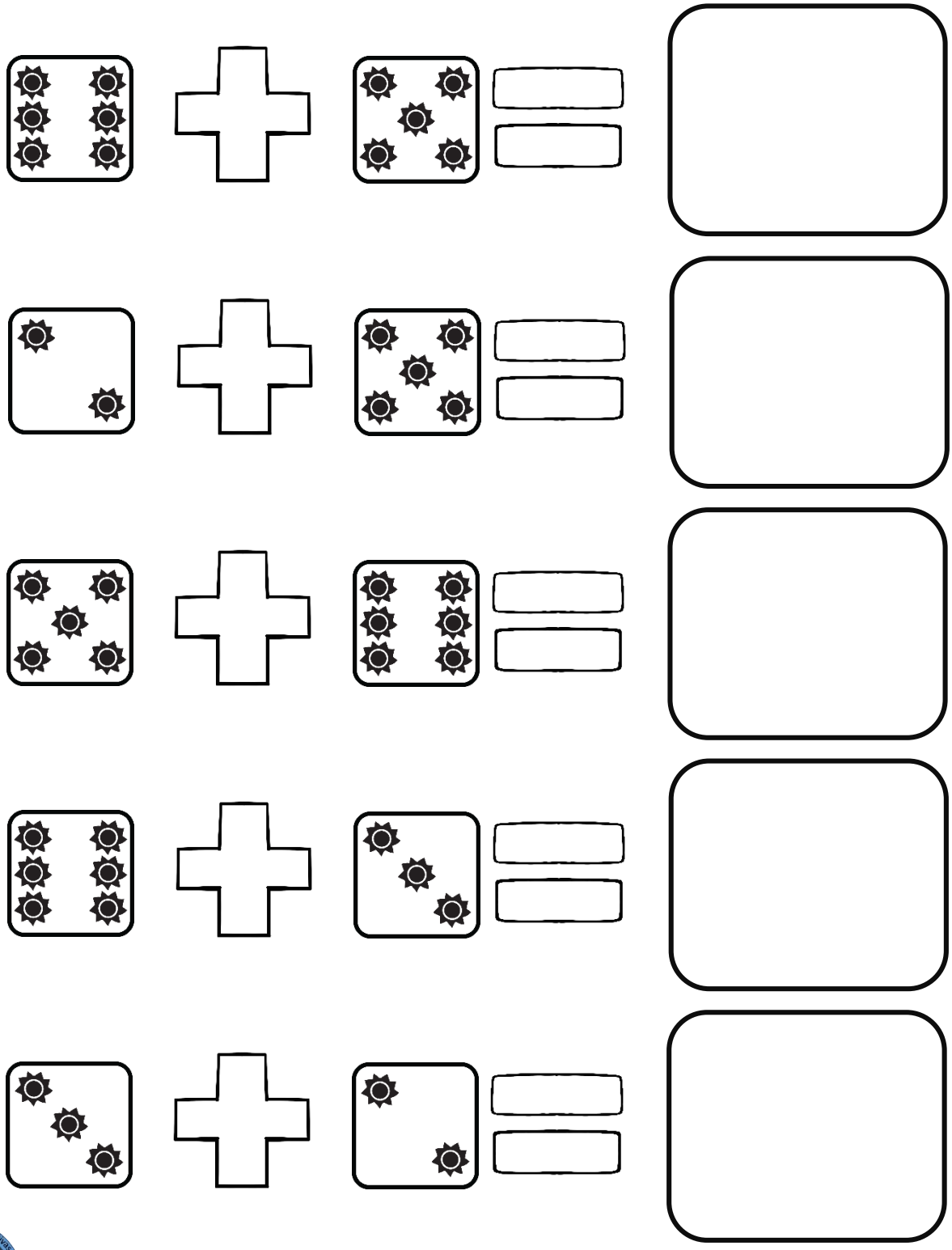

Sumas.

Realiza las siguientes operaciones

http://www.imageneseducativas.com

ImágenesEducativas.com

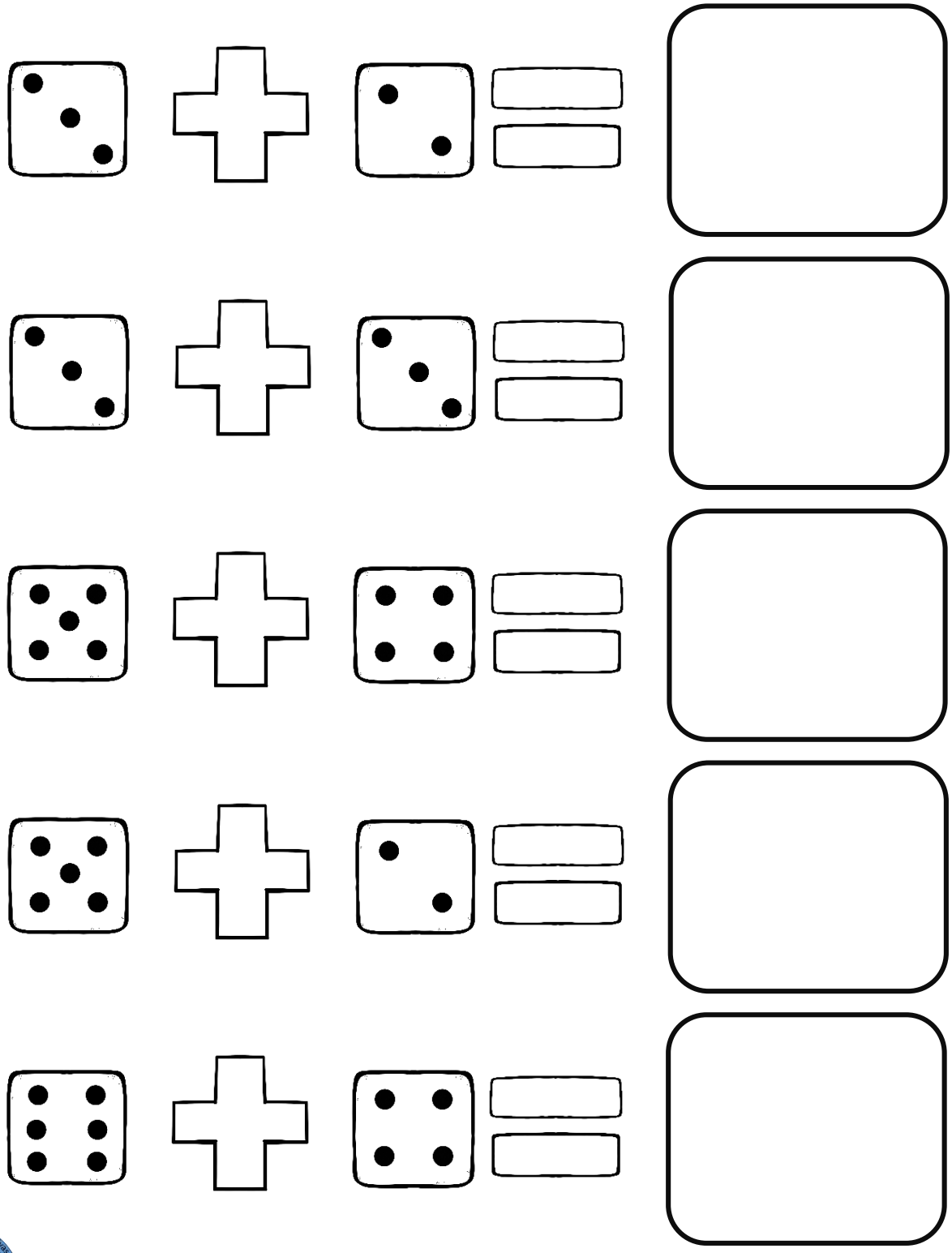

Sumas.

Realiza las siguientes operaciones

http://www.imagenes educativas.com

ImágenesEducativas.com

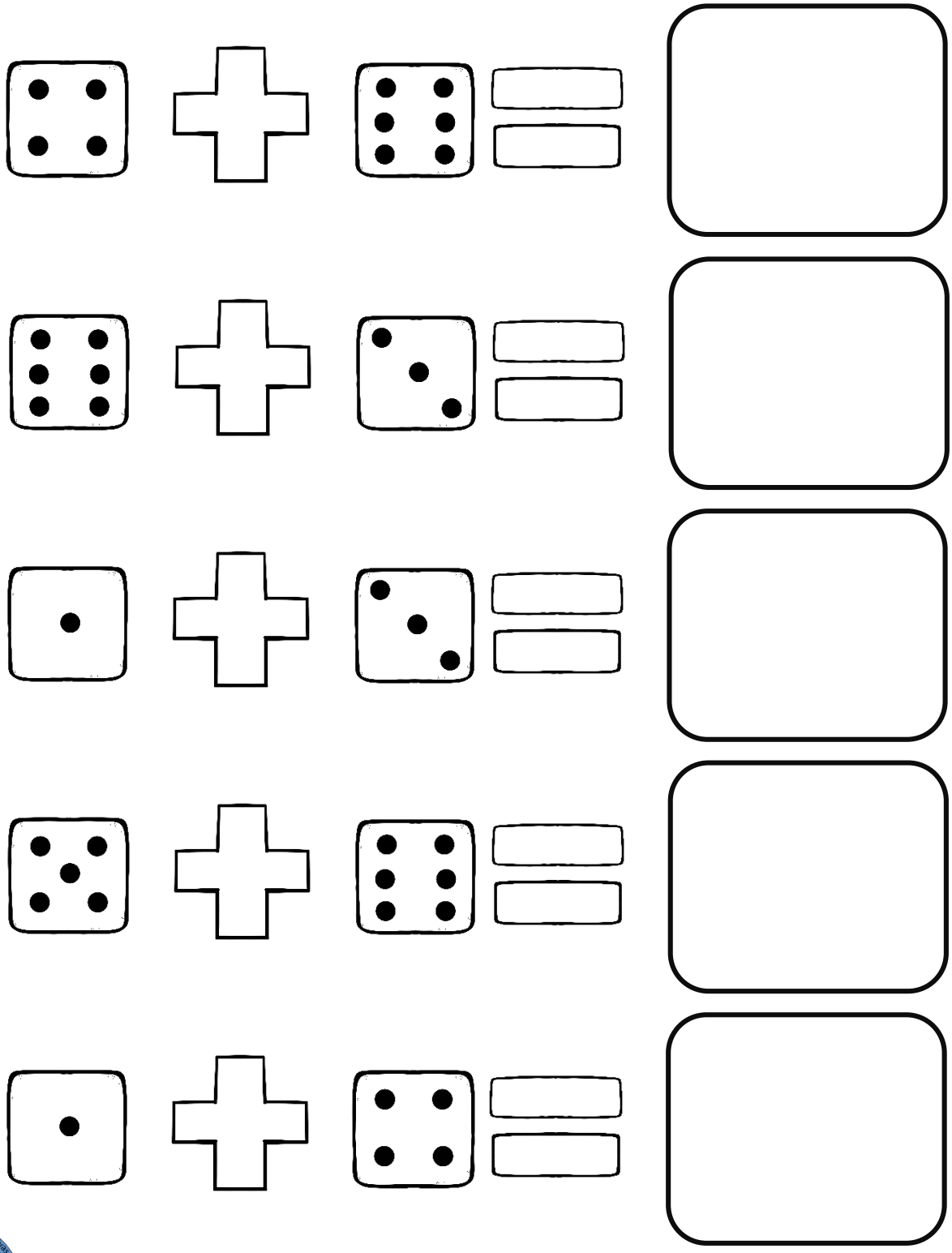

Sumas.

Realiza las siguientes operaciones

http://www.imagenes educativas.com

ImágenesEducativas.com

Sumas.

Realiza las siguientes operaciones

1¢ + 5¢ = ☐

10¢ + 1¢ = ☐

10¢ + 1¢ = ☐

5¢ + 10¢ = ☐

25¢ + 1¢ = ☐

http://www.imageneseducativas.com
ImágenesEducativas.com
@ucelia

ImágenesEducativas.com

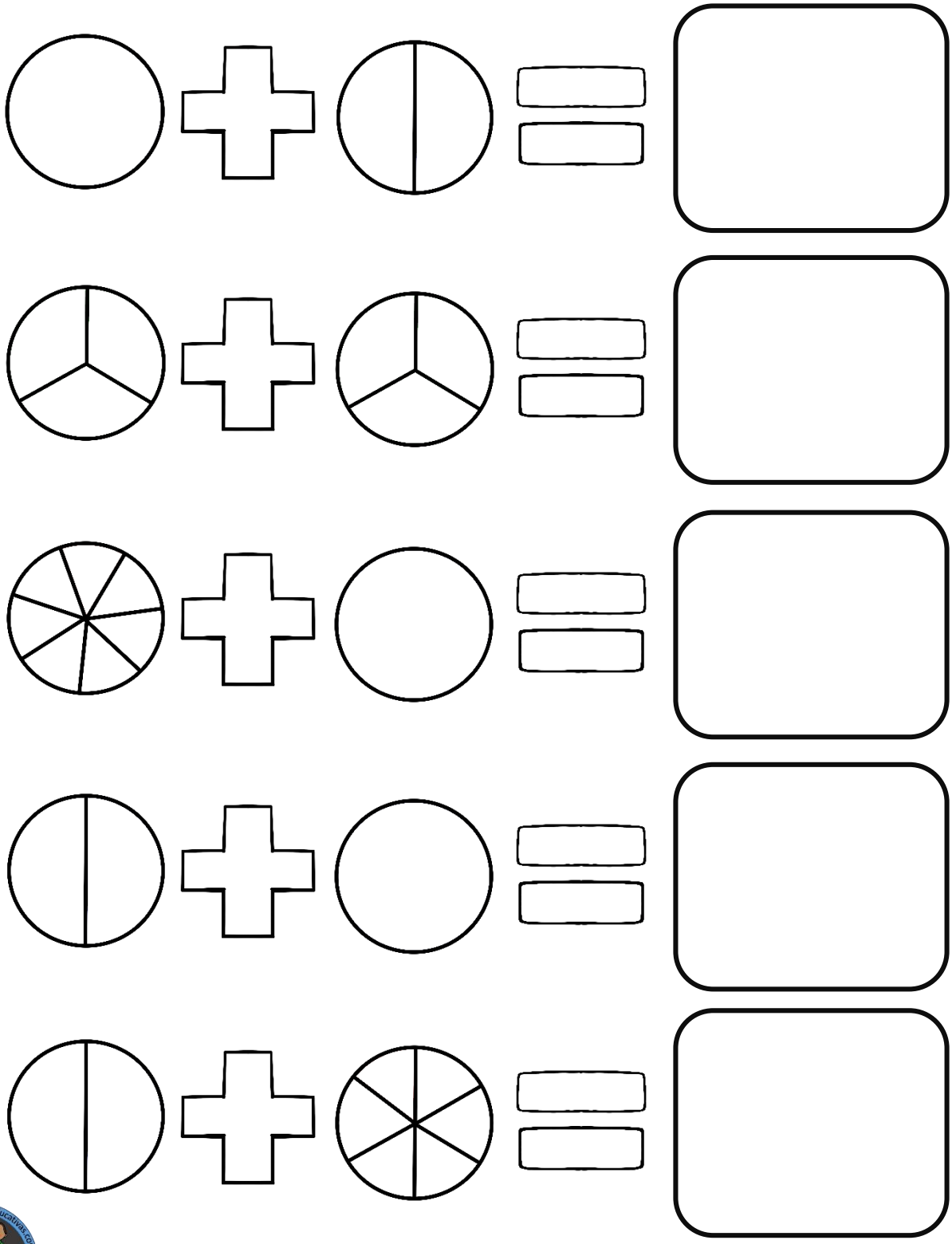

Sumas.

Realiza las siguientes operaciones

http://www.imagenes educativas.com